# Sada diagramů č. 19b – Zadání 31. 3. 2016 / Kontrola 7. 4. 2016

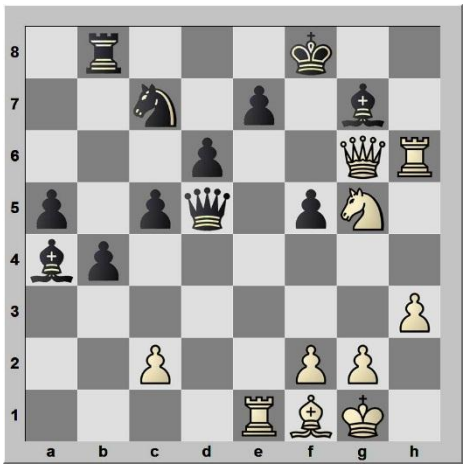

*Diagram 1 – Bílý na tahu vyhraje*

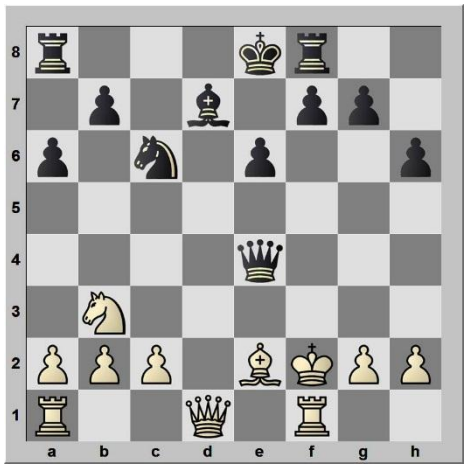

*Diagram 2 – Bílý na tahu vyhraje*

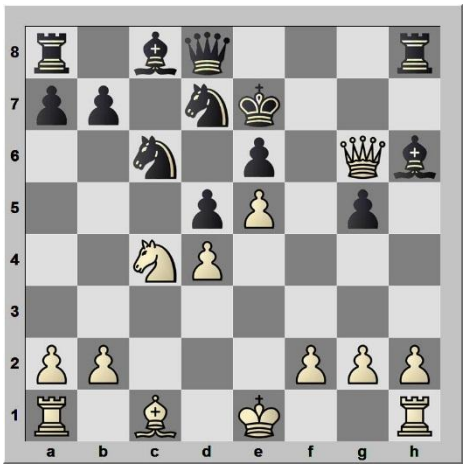

*Diagram 3 – Bílý na tahu vyhraje*

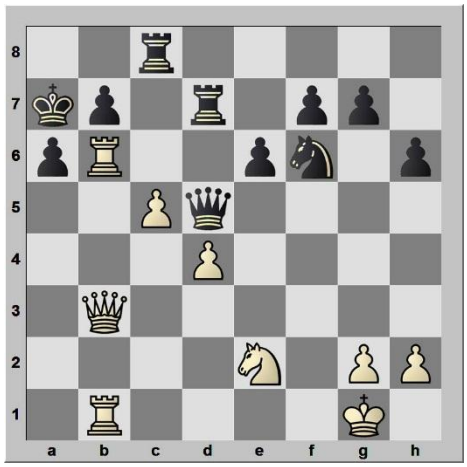

*Diagram 4 – Bílý na tahu vyhraje*

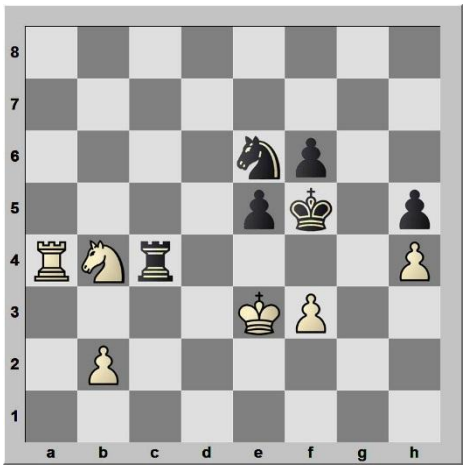

*Diagram 5 – Bílý na tahu vyhraje*

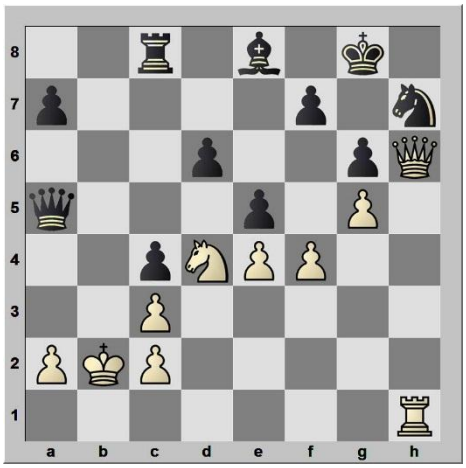

*Diagram 6 - Bílý na tahu vyhraje*

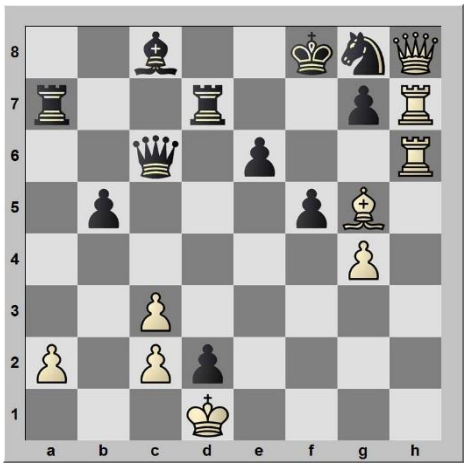

*Diagram 7 – Bílý na tahu vyhraje*

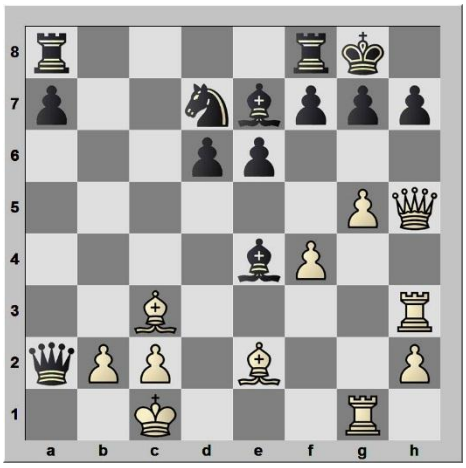

*Diagram 8 – Bílý na tahu vyhraje*

## Bonusové diagramy

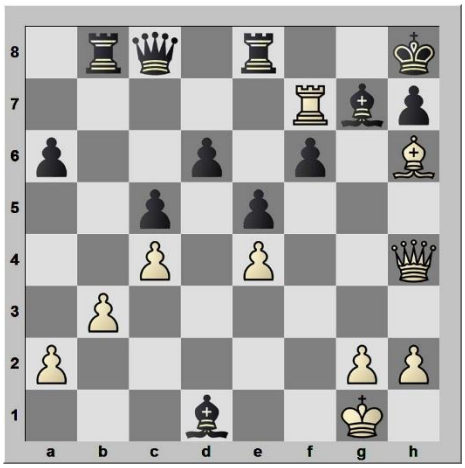

*Diagram 9 – Bílý na tahu vyhraje*

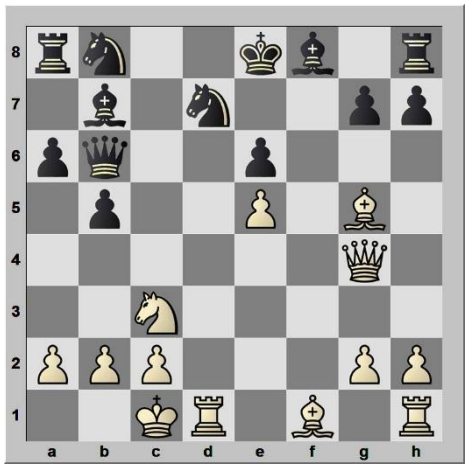

*Diagram 10 – Bílý na tahu vyhraje*