Sada diagramů č. 19d – K procvičení 31. 3. 2016

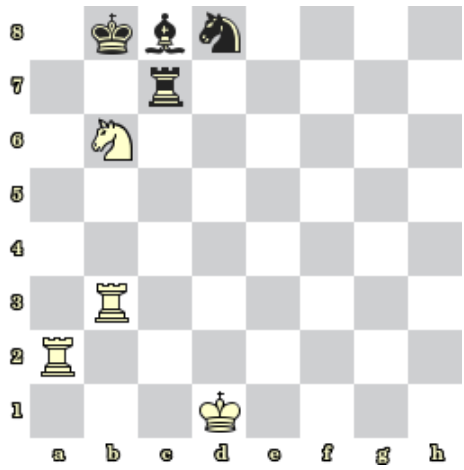

Diagram 1 – BNT – Mat 1. tahem

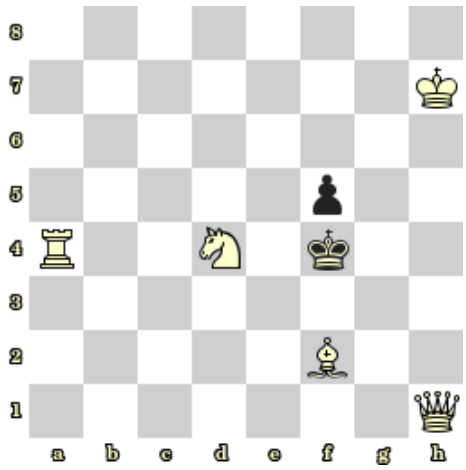

Diagram 2 – BNT – Mat 1. tahem

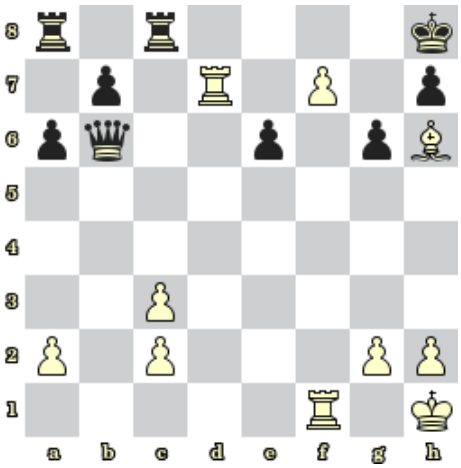

Diagram 3 – BNT – Mat 2. tahem

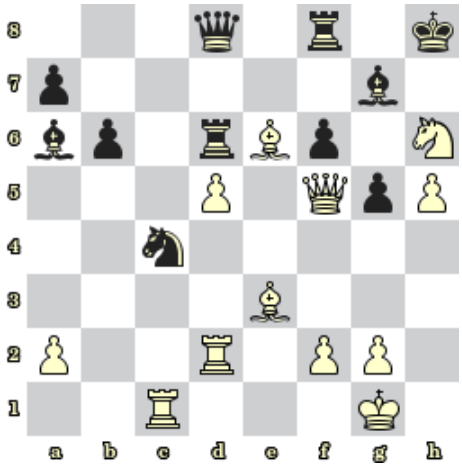

Diagram 4 – BNT – Mat 2. tahem

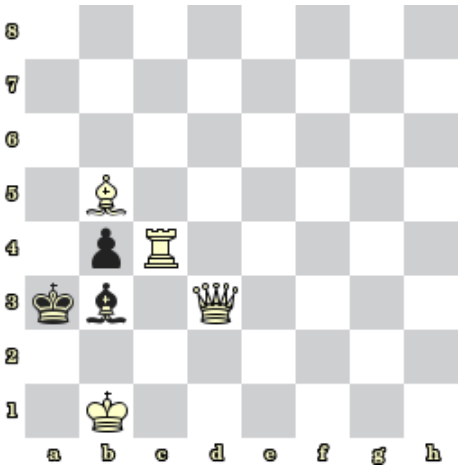

Diagram 5 – BNT – Mat 2. tahem

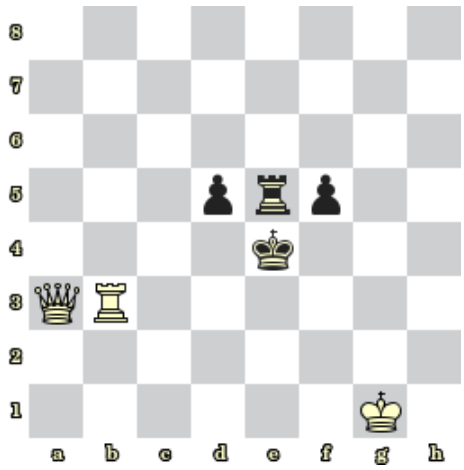

Diagram 6 – BNT – Mat 2. tahem