Sada diagramů č. 25a - Zadání 12. 5. 2016 / Kontrola 17. 5. 2016

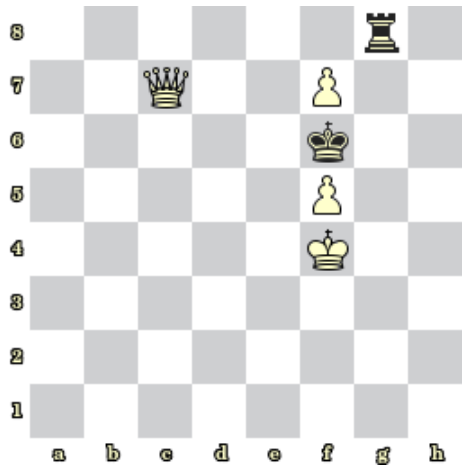

Diagram 1 – Bílý na tahu dá mat 1. tahem

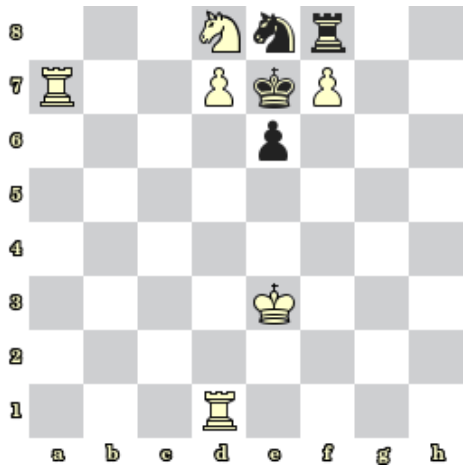

Diagram 2 – Bílý na tahu dá mat 1. tahem

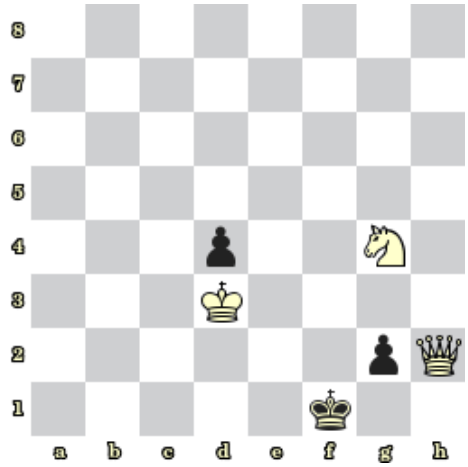

Diagram 3 – Bílý na tahu dá mat 2. tahem

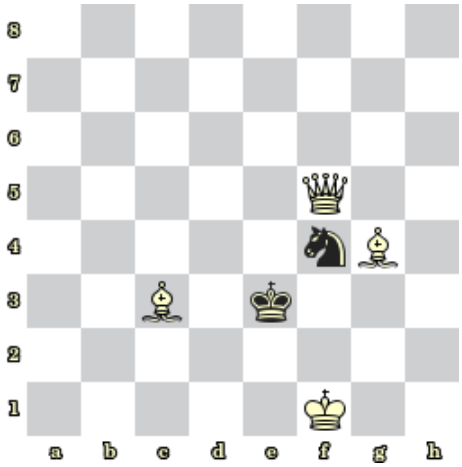

Diagram 4 – Bílý na tahu dá mat 2. tahem

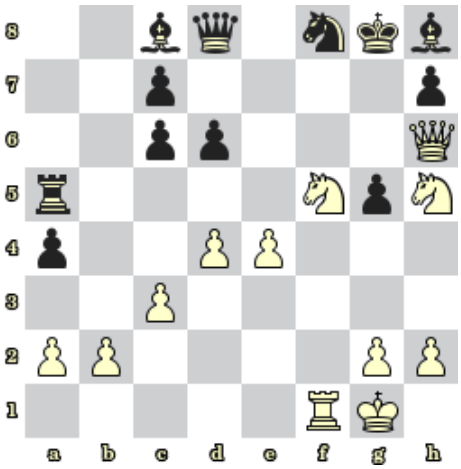

Diagram 5 – Bílý na tahu dá mat 2. tahem

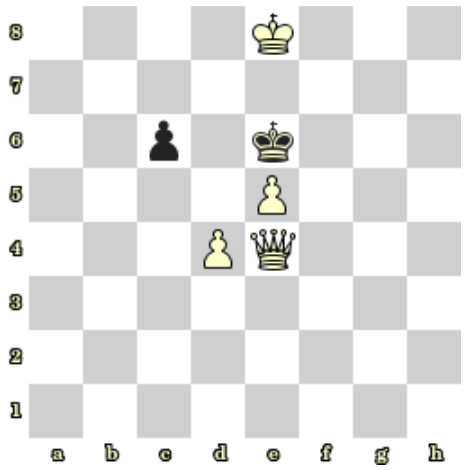

Diagram 6 – Bílý na tahu dá mat 2. tahem

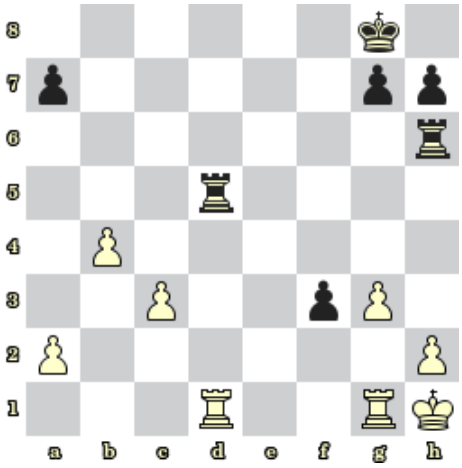

Diagram 7 – Černý na tahu vyhraje

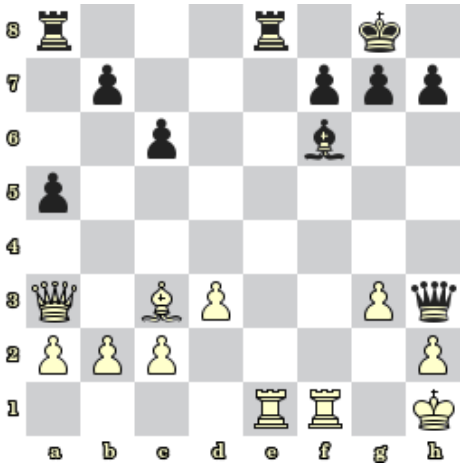

Diagram 8 – Černý na tahu vyhraje

Bonusové diagramy

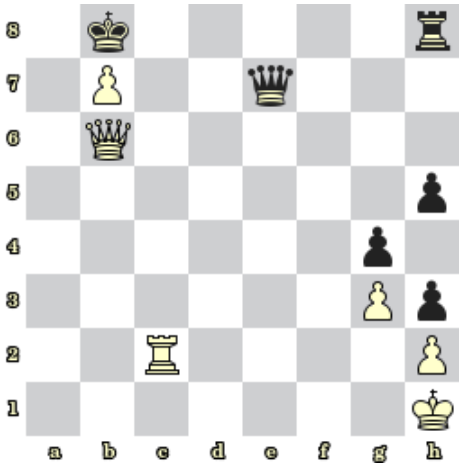

Diagram 9 – Bílý na tahu vyhraje

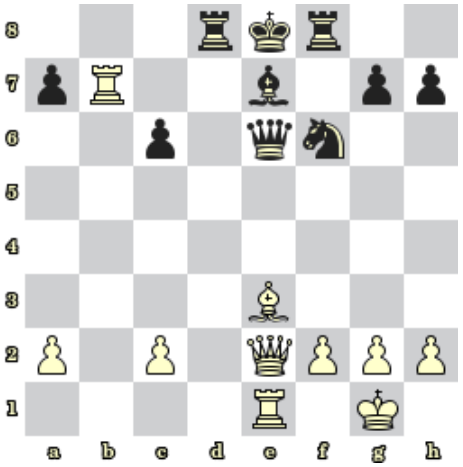

Diagram 10 – Bílý na tahu vyhraje