# Sada diagramů č. 25c - Zadání 12. 5. 2016 / Kontrola 17. 5. 2016

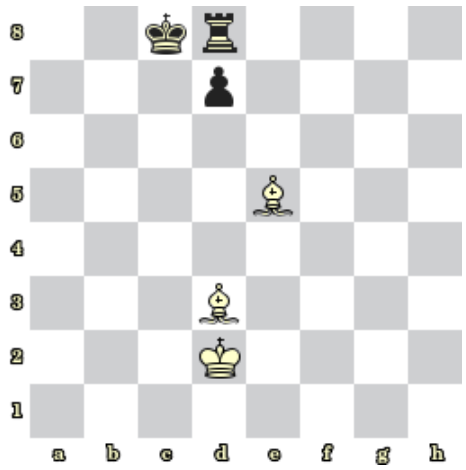

*Diagram 1 – Bílý na tahu dá mat 1. tahem*

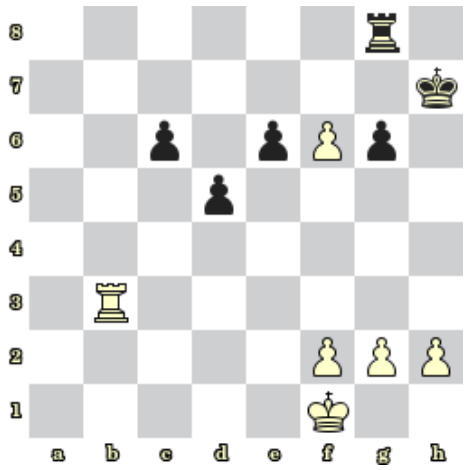

*Diagram 2 – Bílý na tahu dá mat 1. tahem*

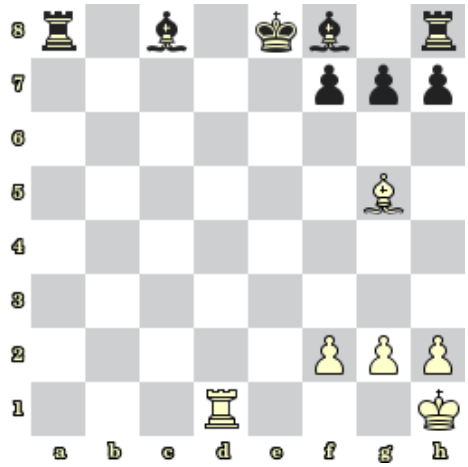

*Diagram 3 – Bílý na tahu dá mat 1. tahem*

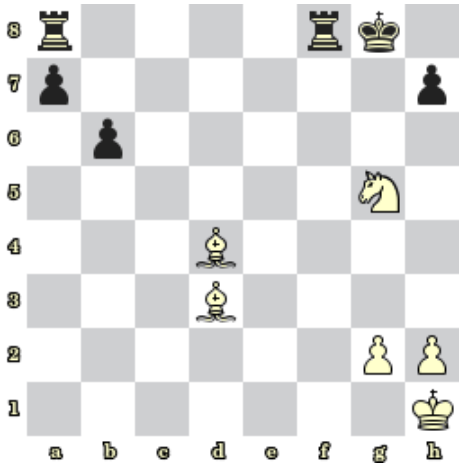

*Diagram 4 – Bílý na tahu dá mat 1. tahem*

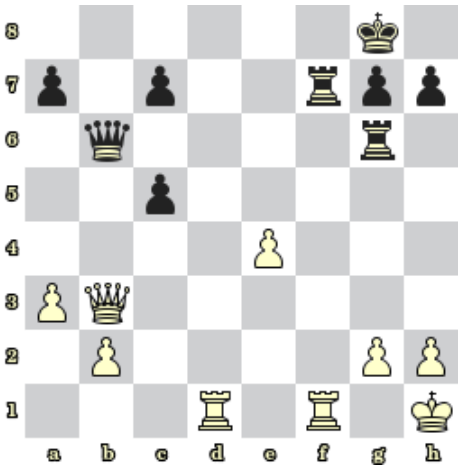

*Diagram 5 – Bílý na tahu dá mat 1. tahem*

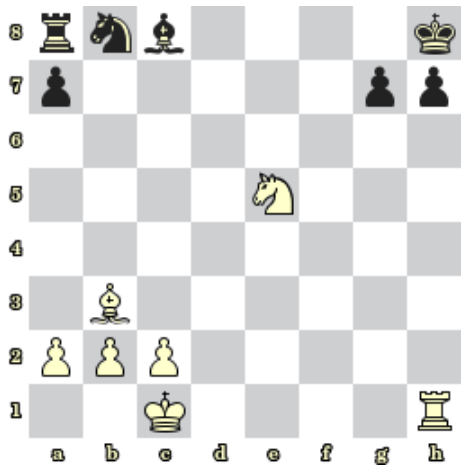

*Diagram 6 – Bílý na tahu dá mat 1. tahem*

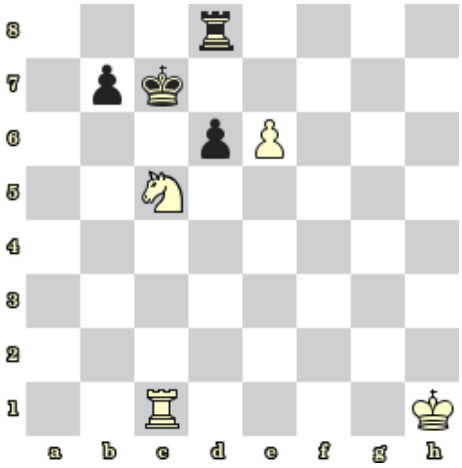

*Diagram 7 – Bílý na tahu dá mat 1. tahem*

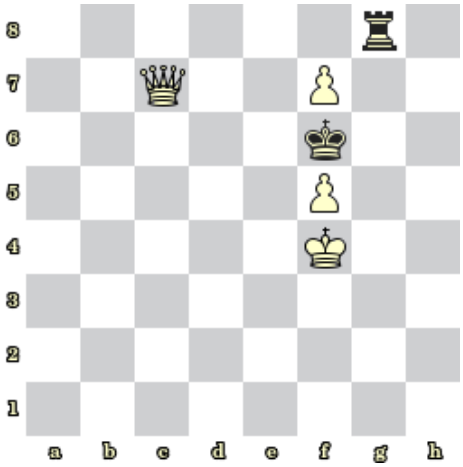

*Diagram 8 – Bílý na tahu dá mat 1. tahem*

## Bonusové diagramy

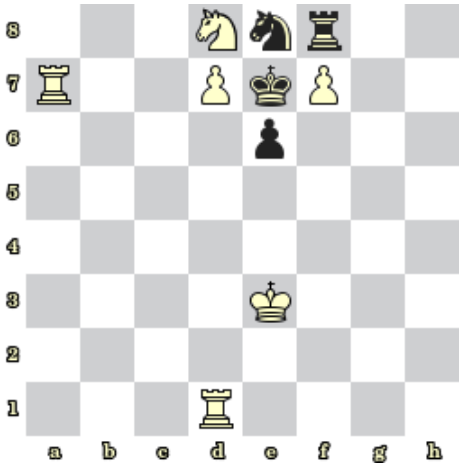

*Diagram 9 – Bílý na tahu dá mat 1. tahem*

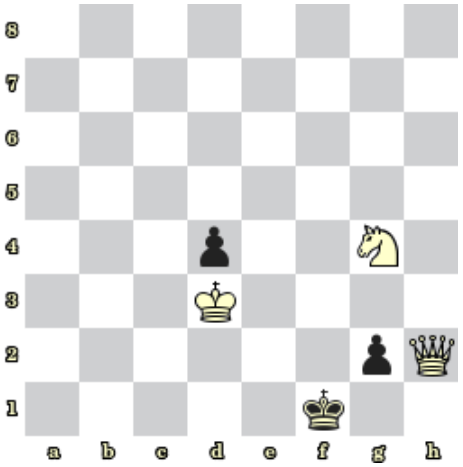

*Diagram 10 – Bílý na tahu dá mat 2. tahem*