Sada diagramů č. 28c - Zadání 2. 6. 2016 / Kontrola 9. 6. 2016

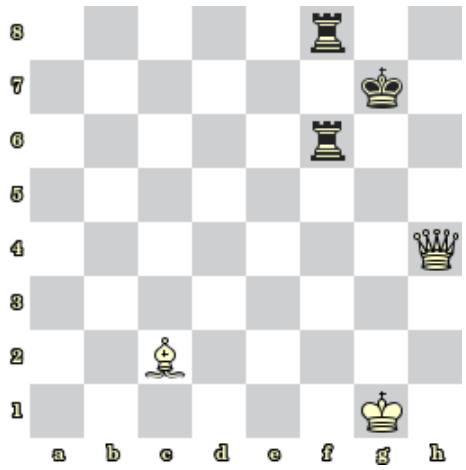

Diagram 1 – Bílý na tahu dá mat 1. tahem

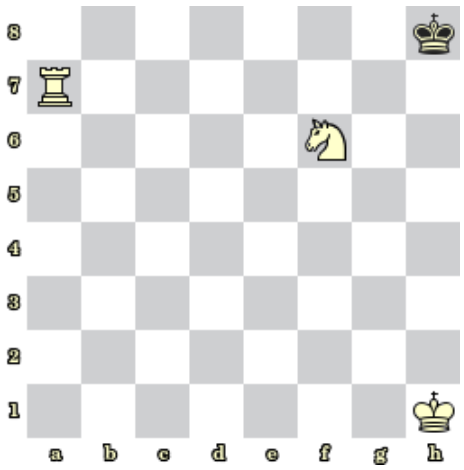

Diagram 2 – Bílý na tahu dá mat 1. tahem

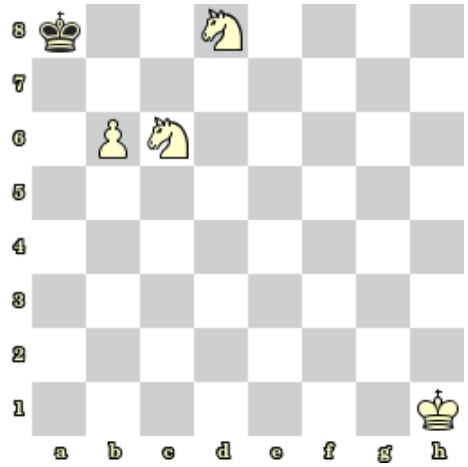

Diagram 3 – Bílý na tahu dá mat 1. tahem

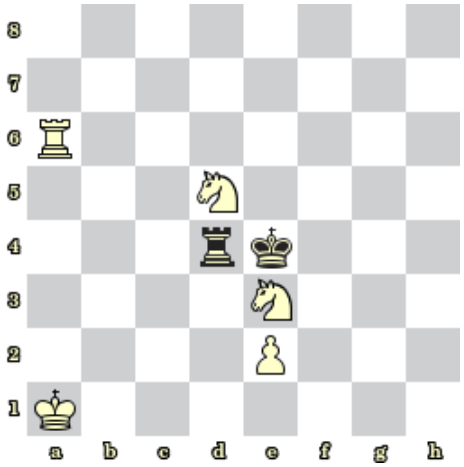

Diagram 4 – Bílý na tahu dá mat 1. tahem

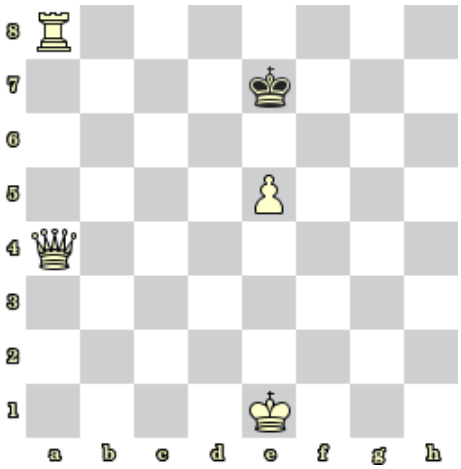

Diagram 5 – Bílý na tahu dá mat 1. tahem

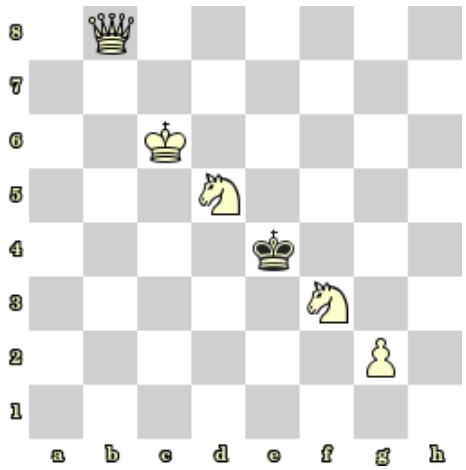

Diagram 6 – Bílý na tahu dá mat 1. tahem

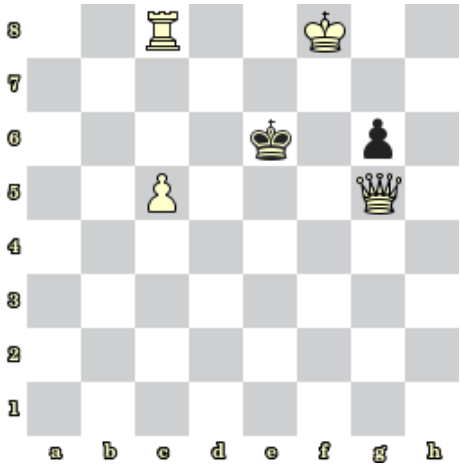

Diagram 7 – Bílý na tahu dá mat 2. tahem

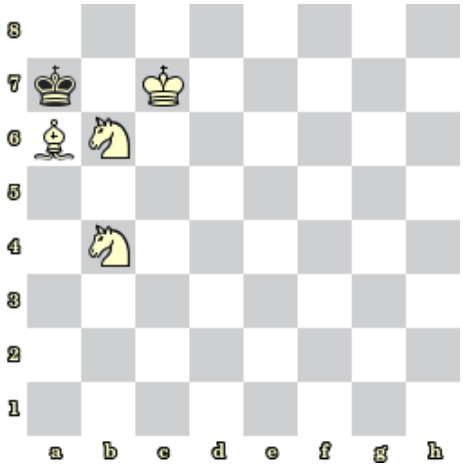

Diagram 8 – Bílý na tahu dá mat 2. tahem

Bonusové diagramy

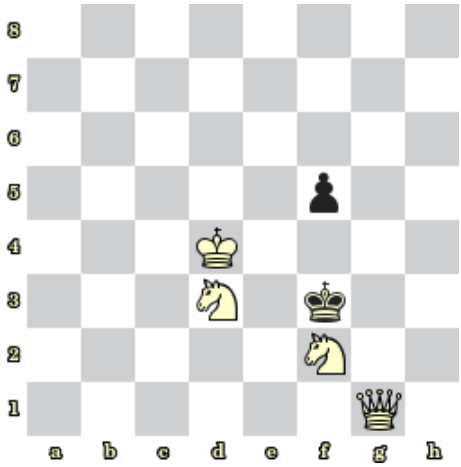

Diagram 9 – Bílý na tahu dá mat 2. tahem

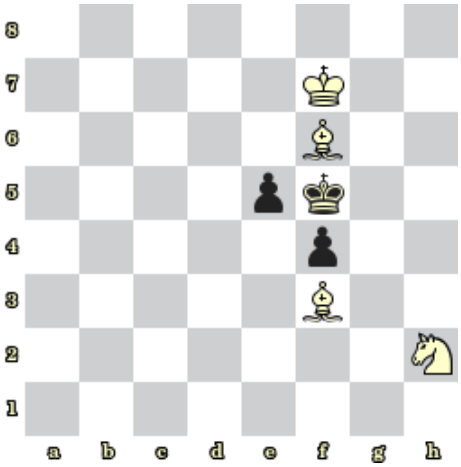

Diagram 10 – Bílý na tahu dá mat 2. tahem