Sada diagramů č. 12b – Zadání 12. 1. 2017 / Kontrola 19. 1. 2017

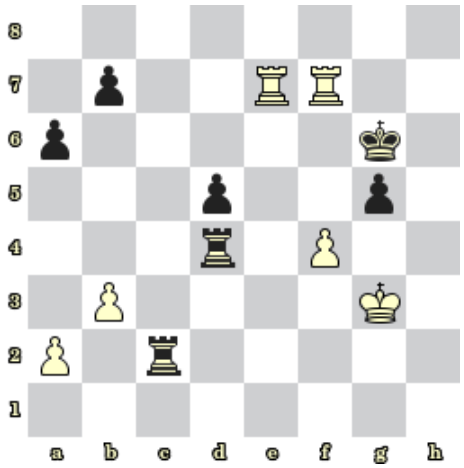

*1)

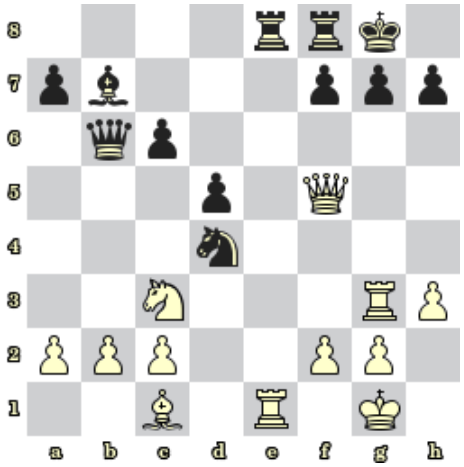

BNT – Najděte matovou kombinaci (1047)*

*2)

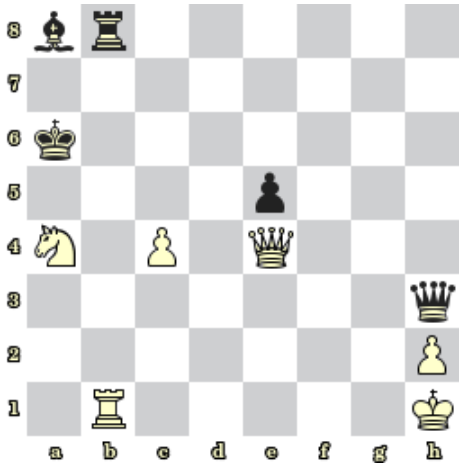

BNT – Najděte matovou kombinaci (1049)*

*3)

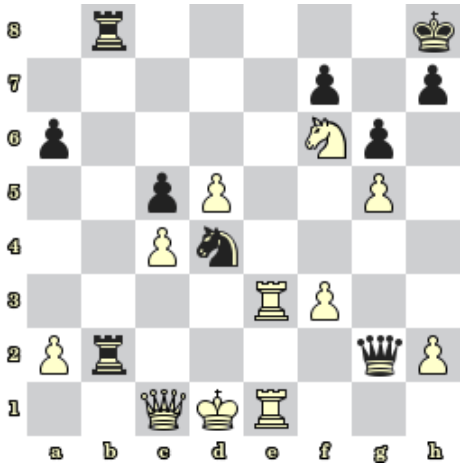

BNT – Najděte matovou kombinaci (1050)*

*4)

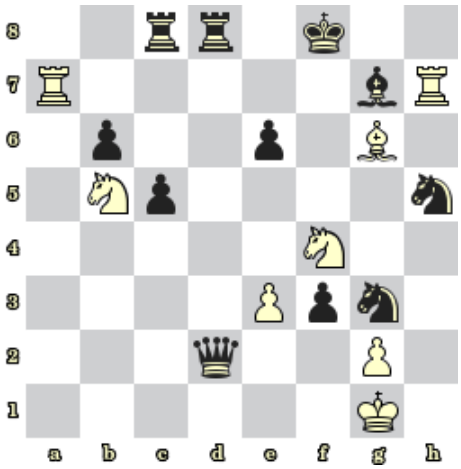

ČNT – Najděte matovou kombinaci (1053)*

*5)

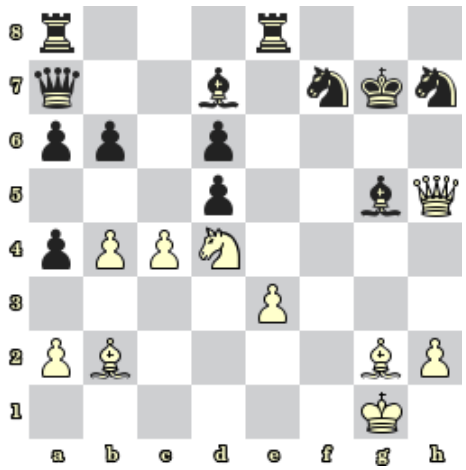

BNT – Najděte matovou kombinaci (1054)*

*6)

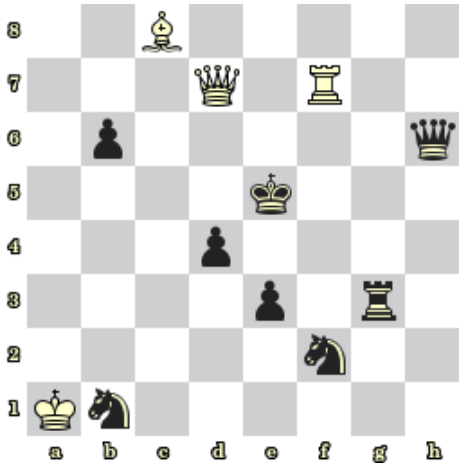

BNT – Najděte matovou kombinaci (1055)*

*7)

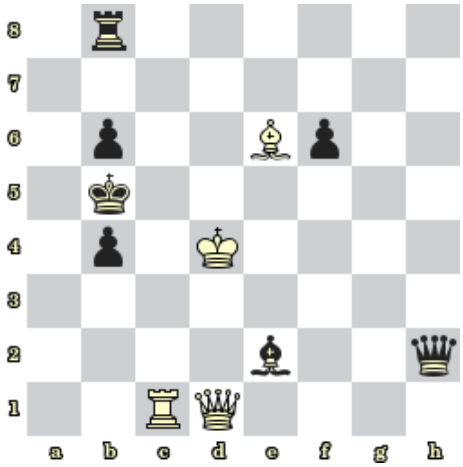

BNT – Najděte matovou kombinaci (1056)*

8) BNT – Najděte matovou kombinaci (1057)

Bonusové diagramy

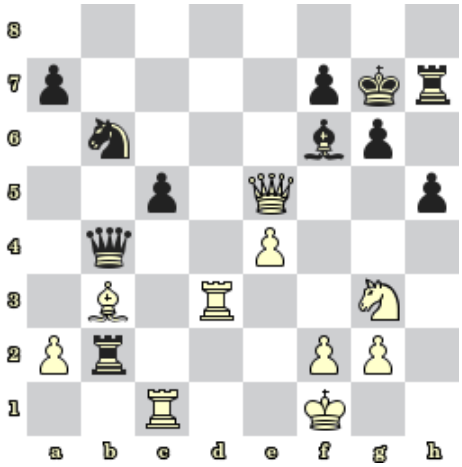

*9)

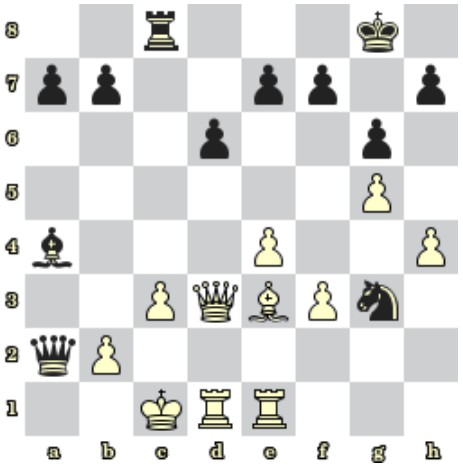

BNT – Najděte matovou kombinaci (1043)*

10) ČNT – Najděte matovou kombinaci (1044)