# Sada diagramů č. 12c - Zadání 12. 1. 2017 / Kontrola 19. 1. 2017

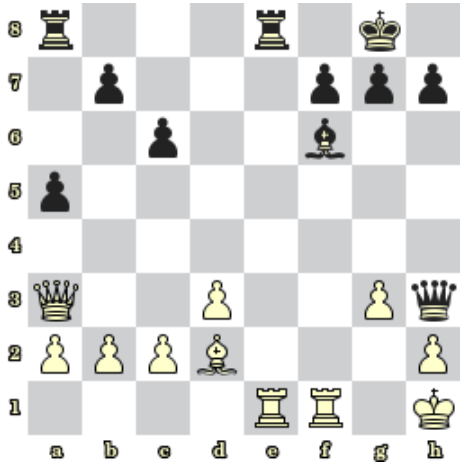

*1)

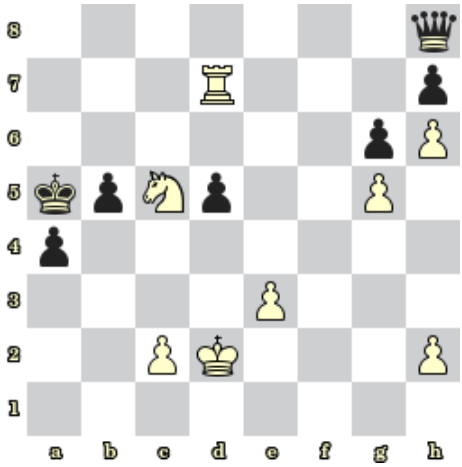

Černý na tahu vyhraje (1036)*

*2)

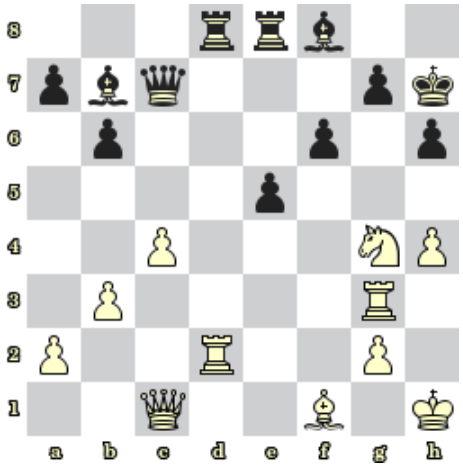

Bílý na tahu vyhraje (1038)*

*3)

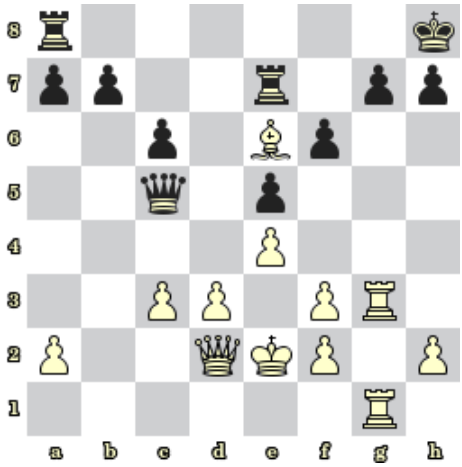

Bílý na tahu vyhraje (1039)*

*4)

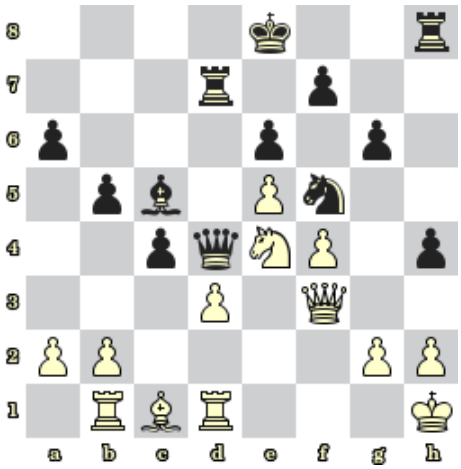

Bílý na tahu vyhraje (1040)*

*5)

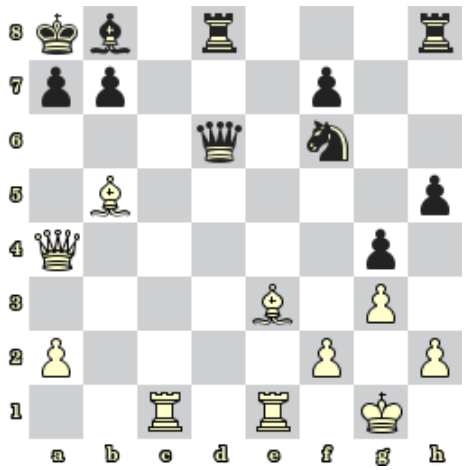

Černý na tahu vyhraje (1041)*

*6)

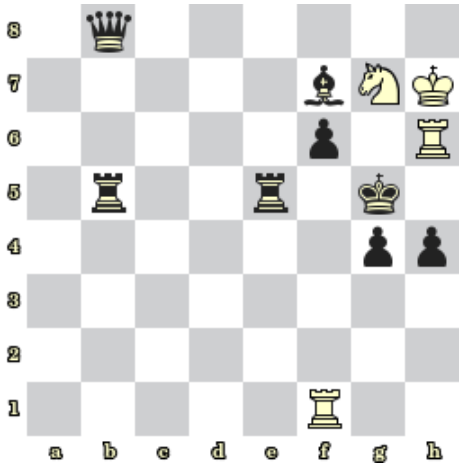

Bílý na tahu vyhraje (1048)*

*7)

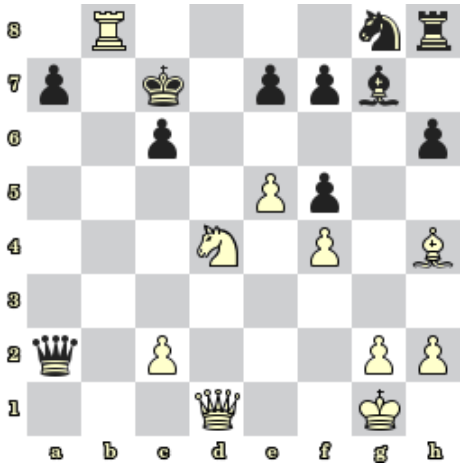

BNT – Mat 3. tahem (1045)*

*8) BNT – Mat 3. tahem (1046)*

## Bonusové diagramy

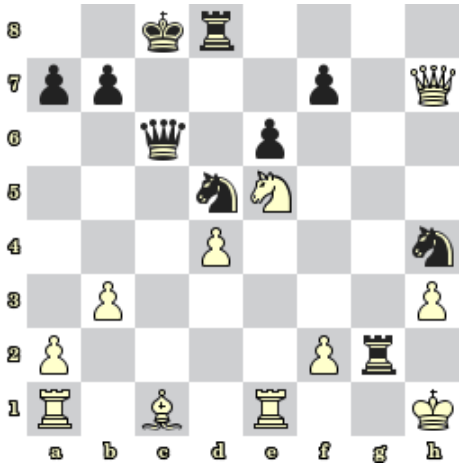

*9)

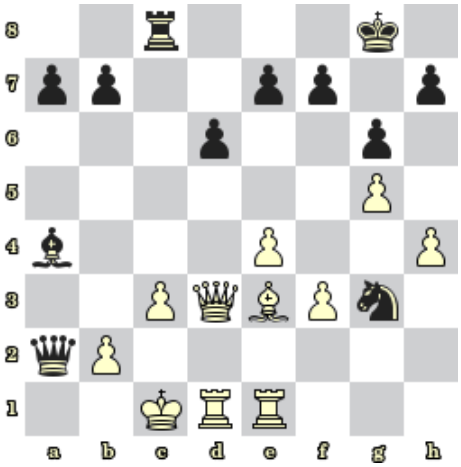

Černý na tahu vyhraje (1037)*

*10) Černý na tahu vyhraje (1044)*