Sada diagramů č. 13c - Zadání 19. 1. 2017 / Kontrola 26. 1. 2017

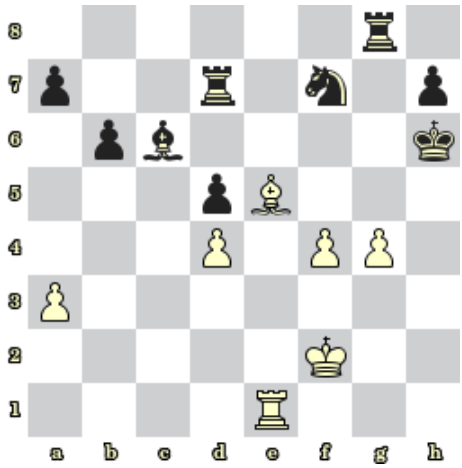

1) Bílý na tahu vyhraje (1065)

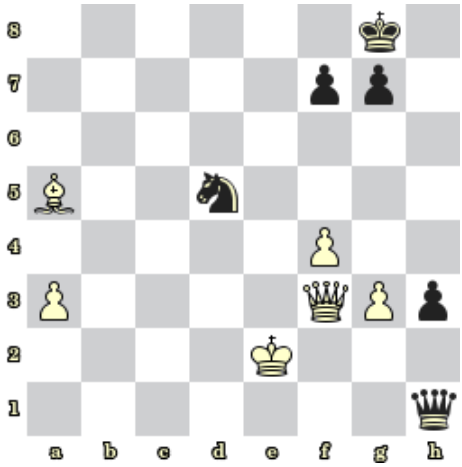

2) Černý na tahu vyhraje (1068)

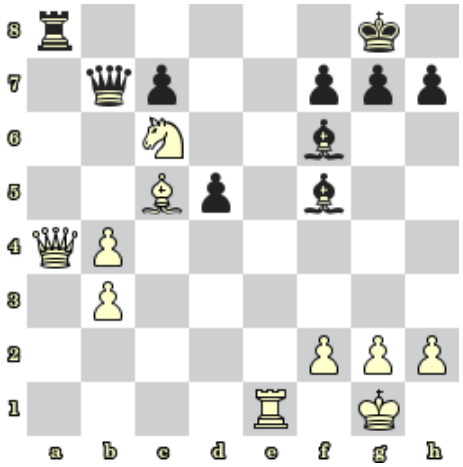

3) Bílý na tahu vyhraje (1070)

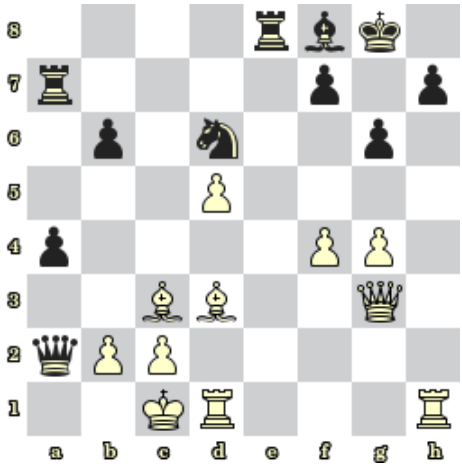

4) Černý na tahu vyhraje (1071)

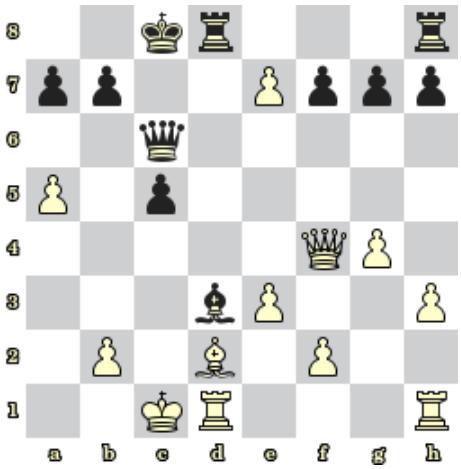

5) Černý na tahu vyhraje (1072)

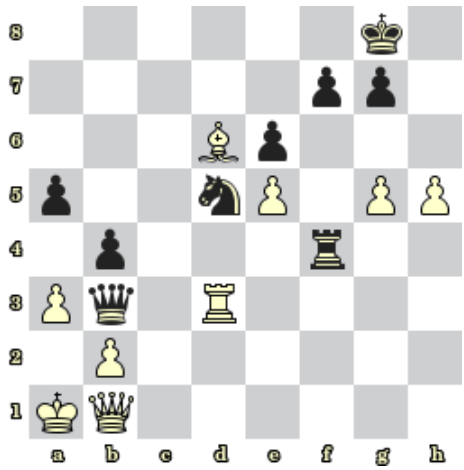

6) Černý na tahu vyhraje (1073)

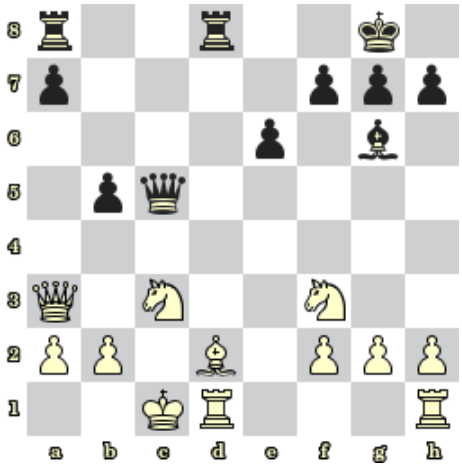

7) Černý na tahu vyhraje (1078)

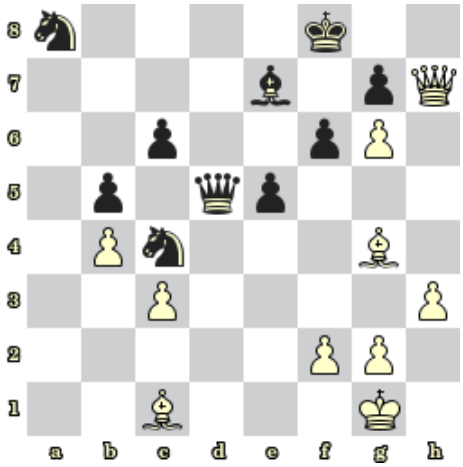

8) Bílý na tahu vyhraje (1079)

Bonusové diagramy

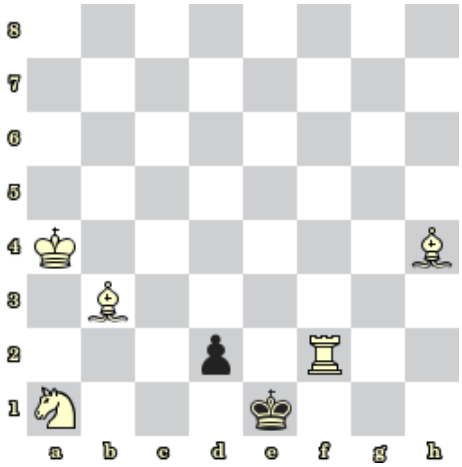

9) BNT dá mat 2. tahem (1088)

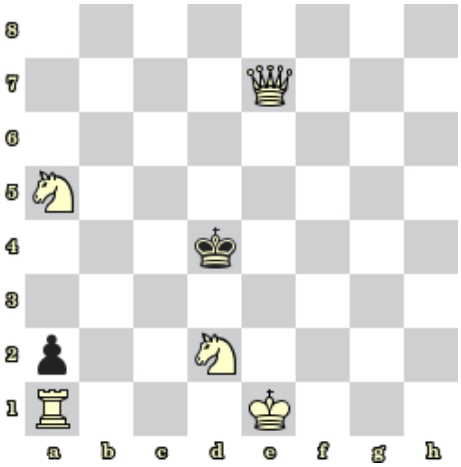

10) BNT dá mat 2. tahem (1089)