Sada diagramů č. 15b – Zadání 2. 2. 2017 / Kontrola 9. 2. 2017

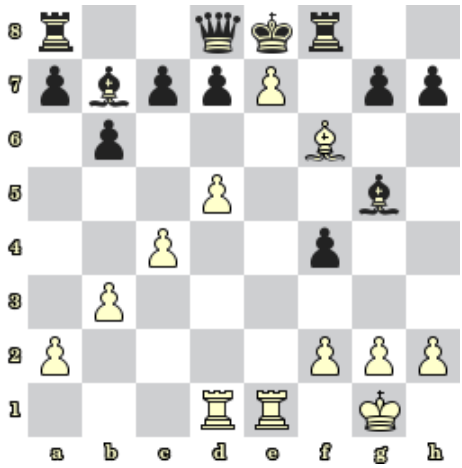

*1)

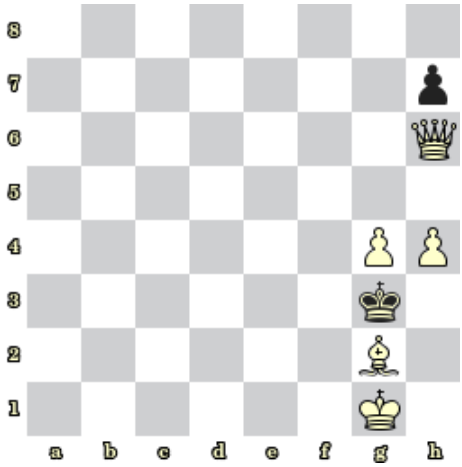

Bílý na tahu dá mat 1. tahem (1122)*

*2)

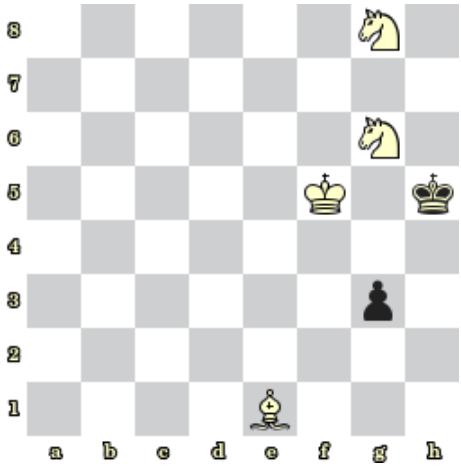

Bílý na tahu dá mat 2. tahem (1123)*

*3)

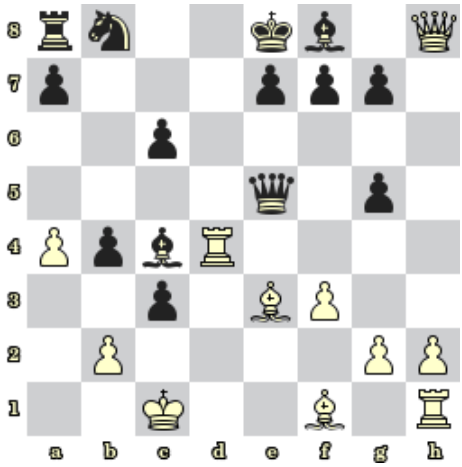

Bílý na tahu dá mat 2. tahem (1124)*

*4)

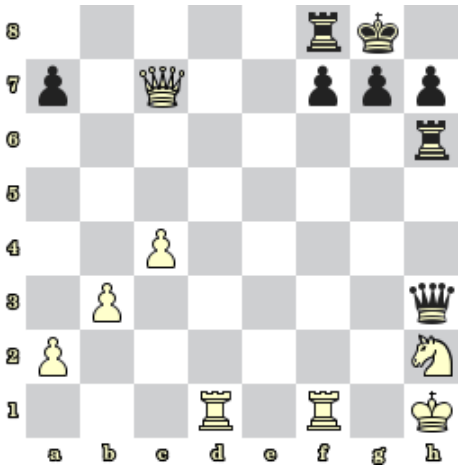

Bílý na tahu dá mat 2. tahem (1125)*

*5)

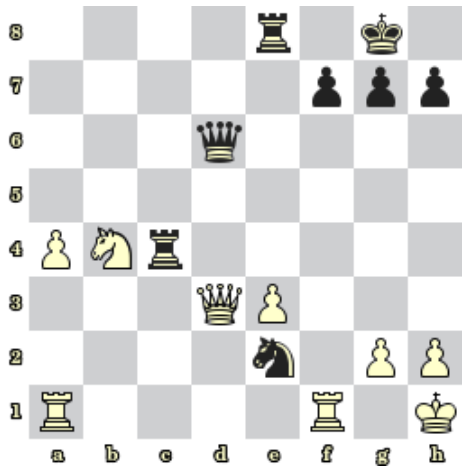

BNT – najděte matovou kombinaci (1126)*

*6)

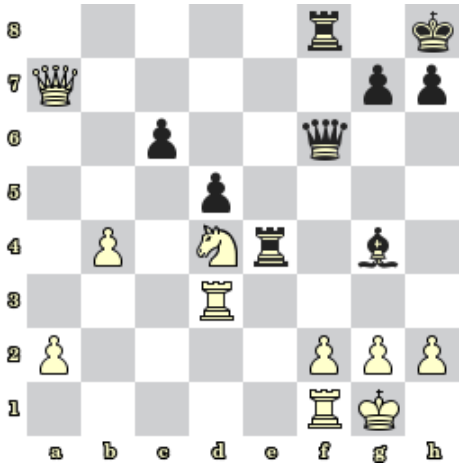

ČNT – najděte matovou kombinaci (1127)*

*7)

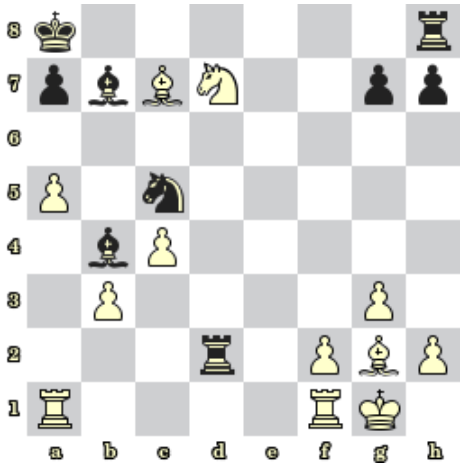

ČNT – Najděte matovou kombinaci (1128)*

8) BNT – Najděte matovou kombinaci (1129)

Bonusové diagramy

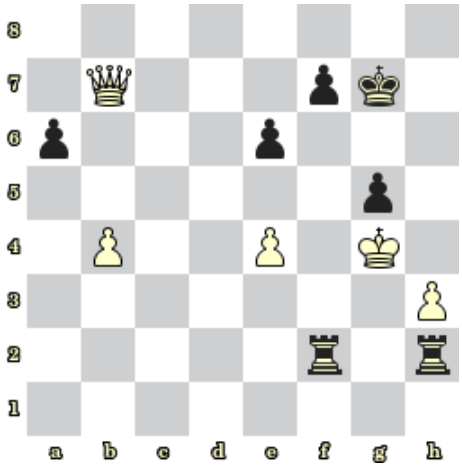

*9)

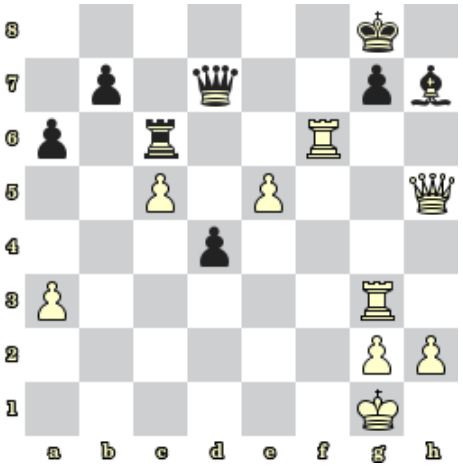

ČNT – najděte matovou kombinaci (1130)*

10) BNT – najděte matovou kombinaci (1131)