Sada diagramů č. 15c - Zadání 2. 2. 2017 / Kontrola 9. 2. 2017

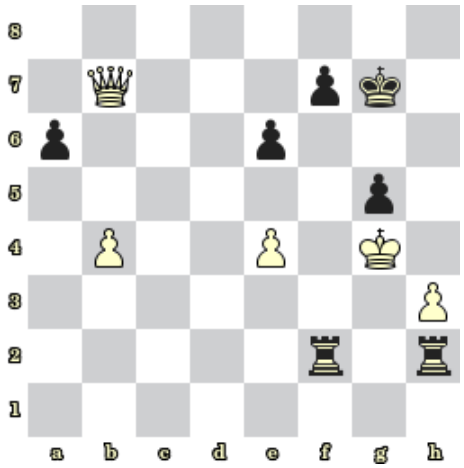

1) ČNT – Najděte matovou kombinaci (1130)

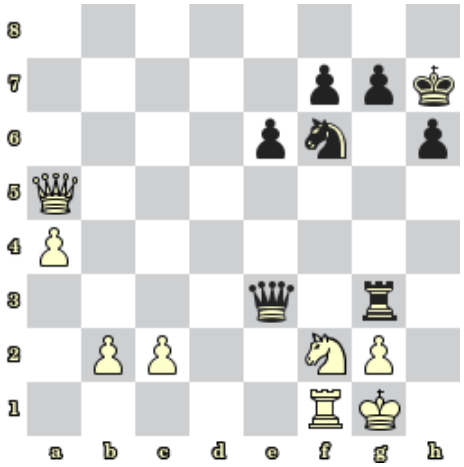

2) ČNT – najděte matovou kombinaci (1132)

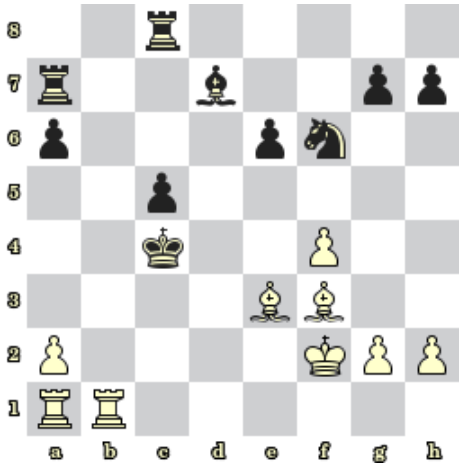

3) BNT – najděte matovou kombinaci (1133)

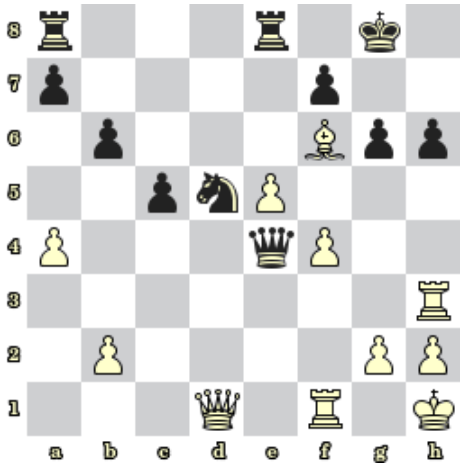

4) Bílý na tahu vyhraje (1134)

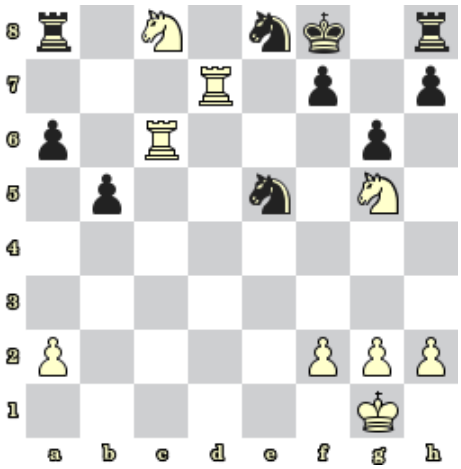

5) BNT – Najděte matovou kombinaci (1135)

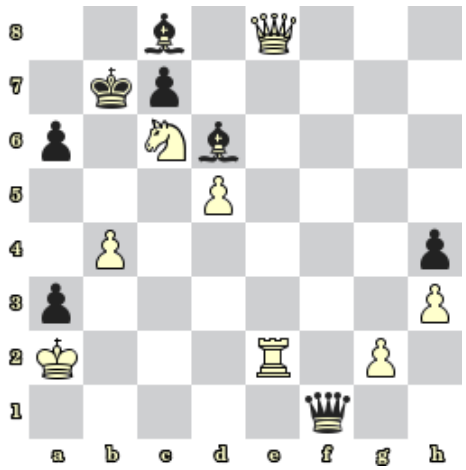

6) BNT – Najděte matovou kombinaci (1136)

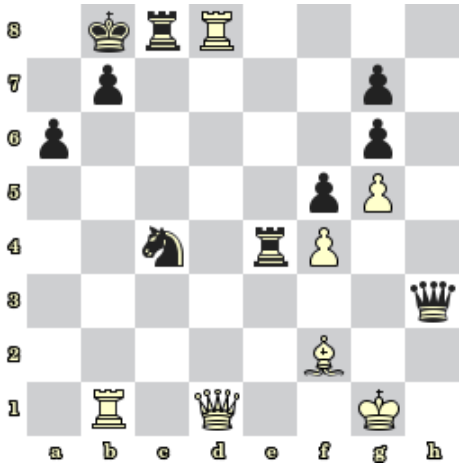

7) BNT – Najděte matovou kombinaci (1137)

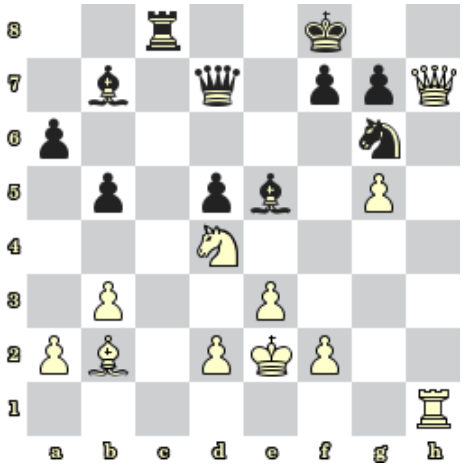

8) Bílý na tahu vyhraje (1138)

Bonusové diagramy

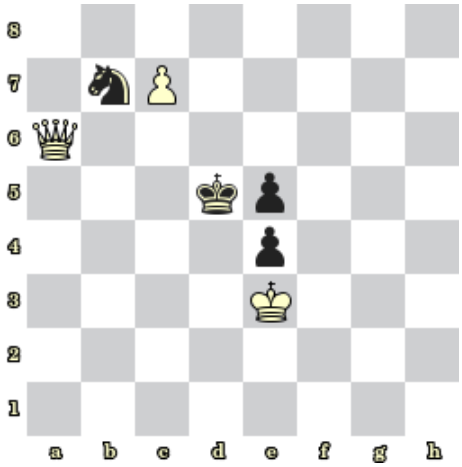

9) BNT dá mat 2. tahem (1139)

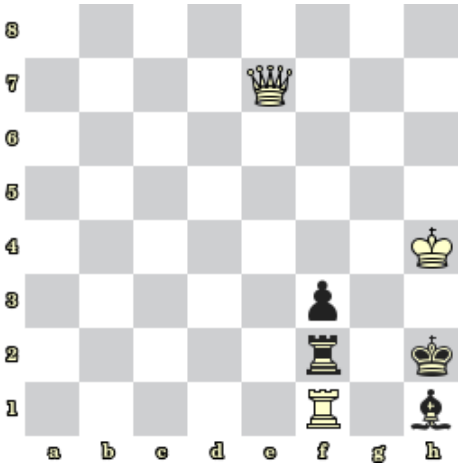

10) BNT dá mat 2. tahem (1140)