Sada diagramů č. 1a - Zadání 22. 9. 2016 / Kontrola 29. 9. 2016

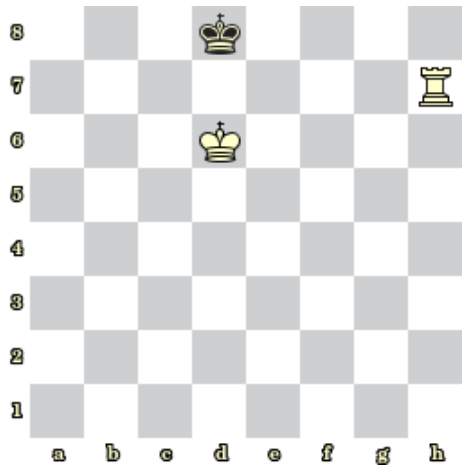

1) Bílý na tahu dá mat 1. tahem (785)

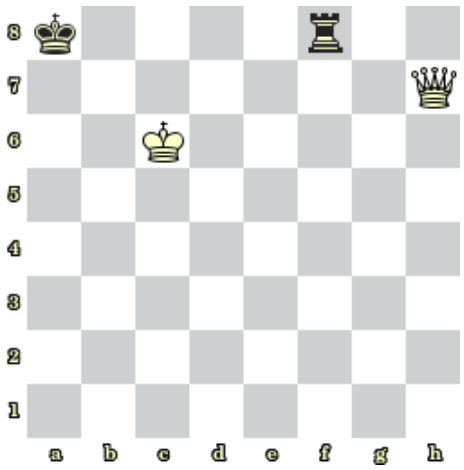

2) Bílý na tahu dá mat 1. tahem (786)

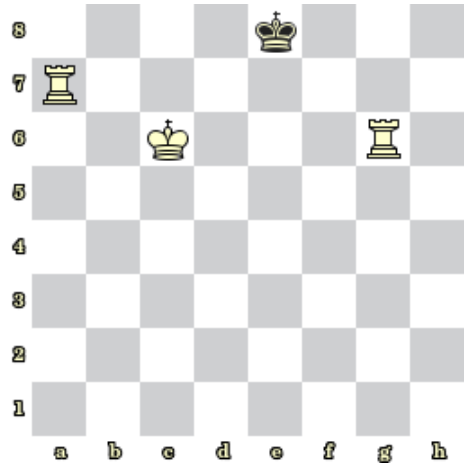

3) Bílý na tahu dá mat 1. tahem (793)

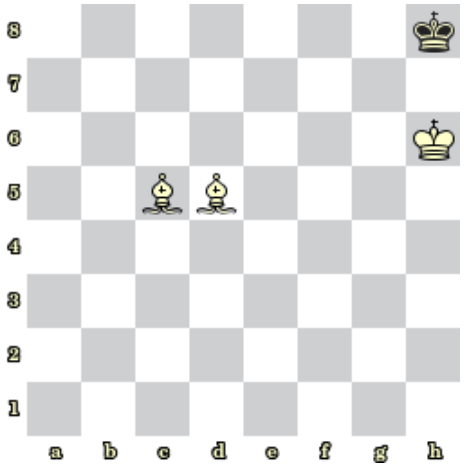

4) Bílý na tahu dá mat 1. tahem (794)

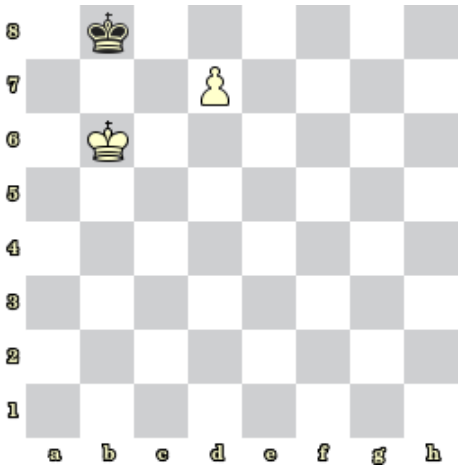

5) Bílý na tahu dá mat 1. tahem (795)

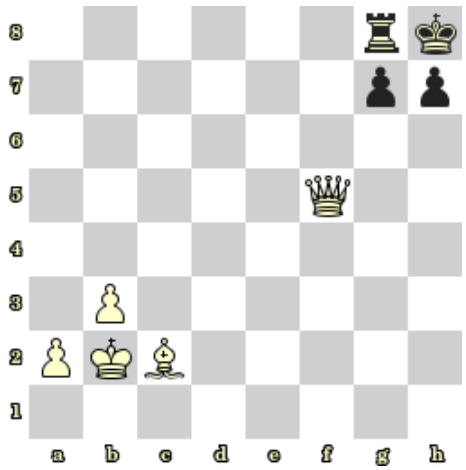

6) Bílý na tahu dá mat 1. tahem (789)

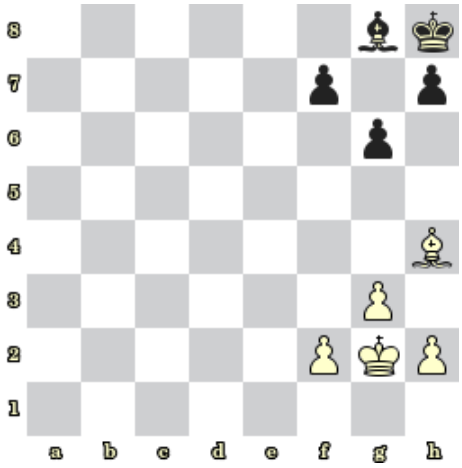

7) Bílý na tahu dá mat 1. tahem (790)

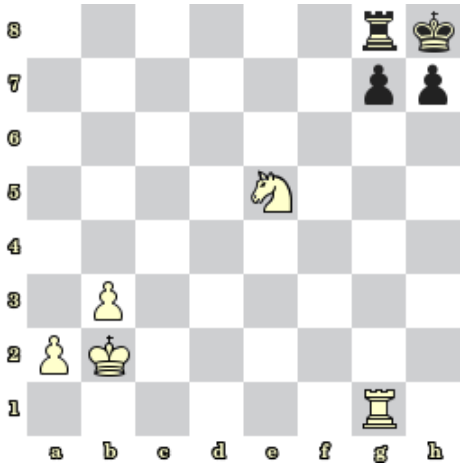

8) Bílý na tahu dá mat 1. tahem (787)

Bonusové diagramy

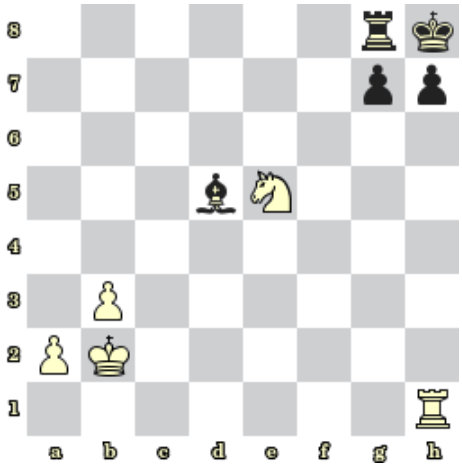

9) Bílý na tahu dá mat 1. tahem (788)

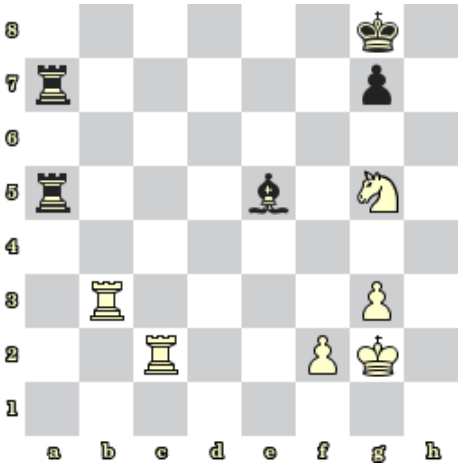

10) Bílý na tahu dá mat 1. tahem (791)