Sada diagramů č. 2a - Zadání 29. 9. 2016 / Kontrola 6. 10. 2016

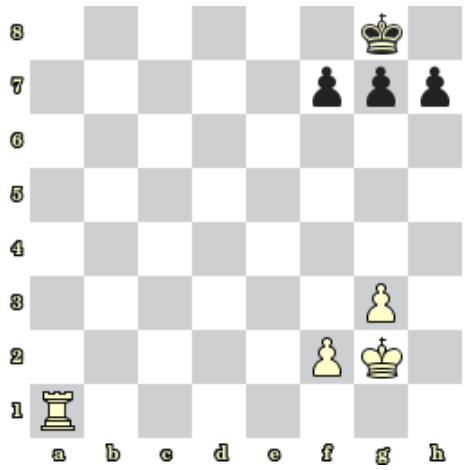

1) Bílý na tahu dá mat 1. tahem (813)

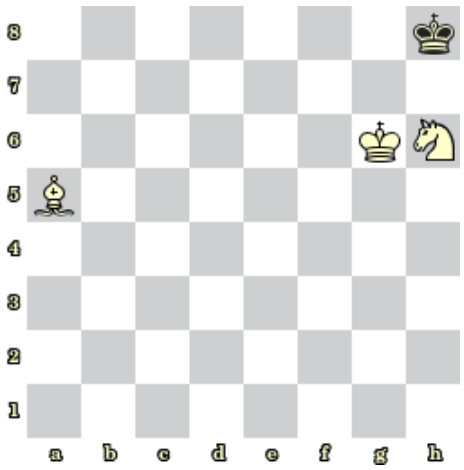

2) Bílý na tahu dá mat 1. tahem (814)

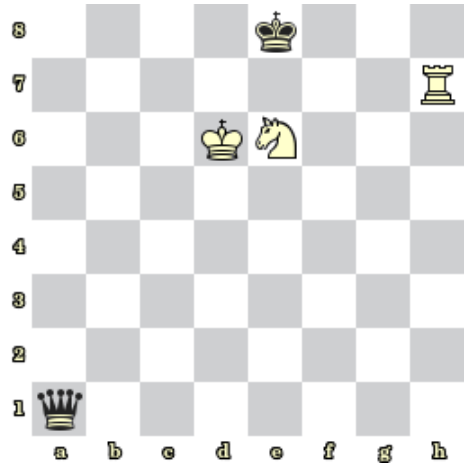

3) Bílý na tahu dá mat 1. tahem (815)

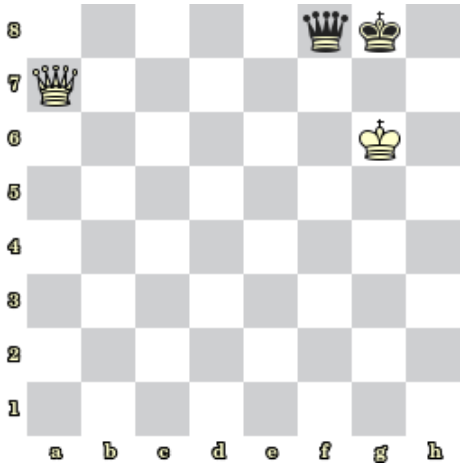

4) Bílý na tahu dá mat 1. tahem (816)

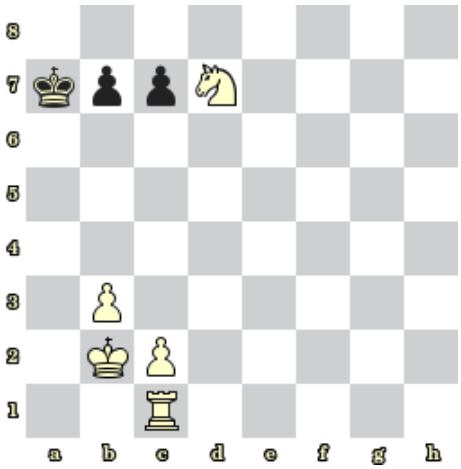

5) Bílý na tahu dá mat 1. tahem (817)

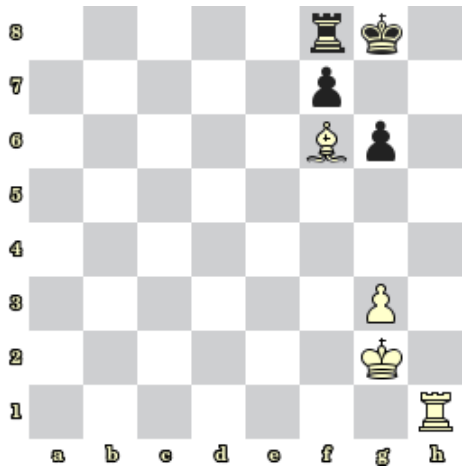

6) Bílý na tahu dá mat 1. tahem (818)

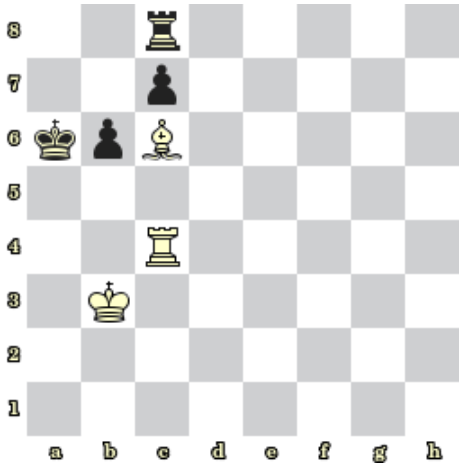

7) Bílý na tahu dá mat 1. tahem (819)

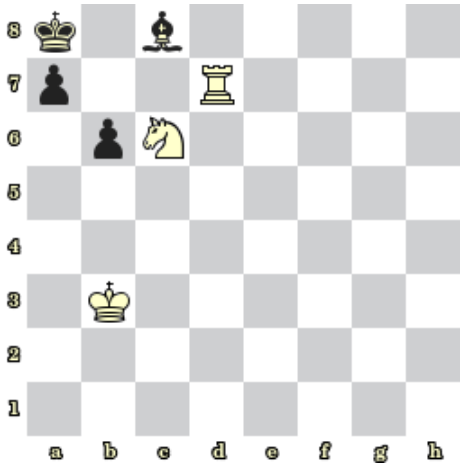

8) Bílý na tahu dá mat 1. tahem (820)

Bonusové diagramy

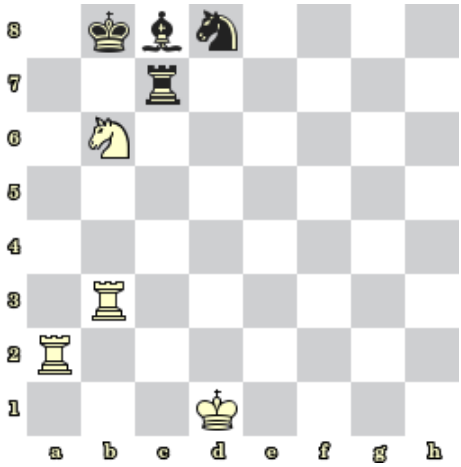

9) Bílý na tahu dá mat 1. tahem (821)

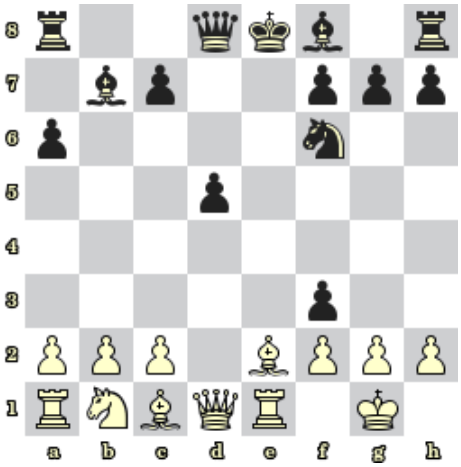

10) Bílý na tahu dá mat 1. tahem (822)