# Sada diagramů č. 2c - Zadání 29. 9. 2016 / Kontrola 6. 10. 2016

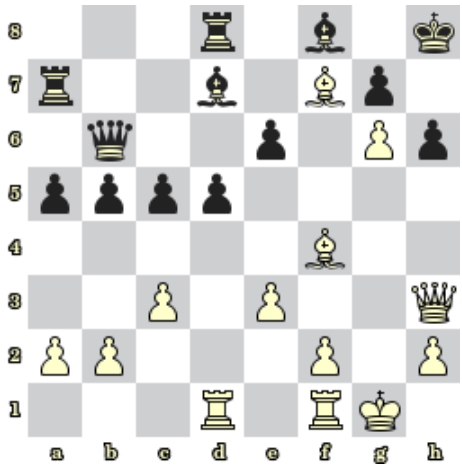

*1)

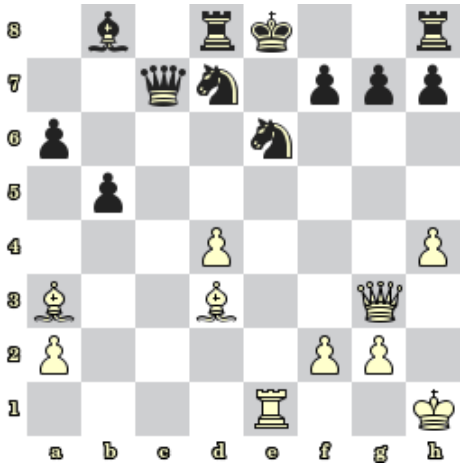

BNT – Najděte matovou kombinaci (829)*

*2)

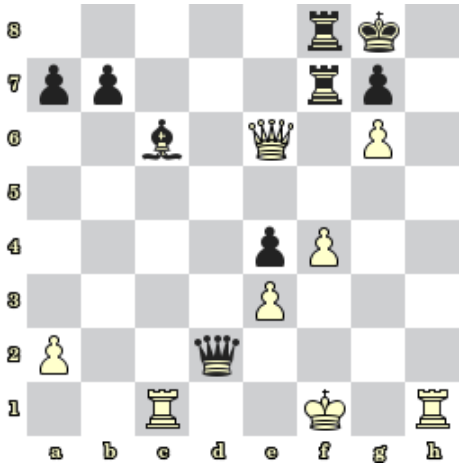

BNT – Najděte matovou kombinaci (825)*

*3)

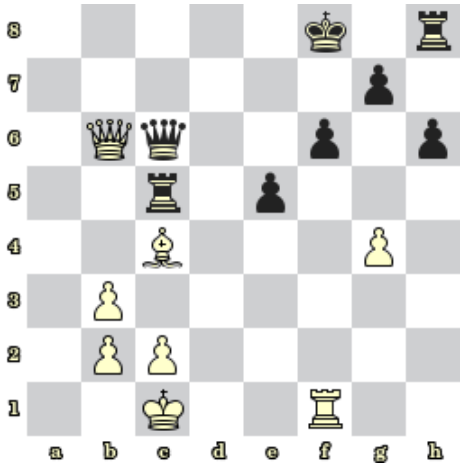

BNT – Najděte matovou kombinaci (833)*

*4)

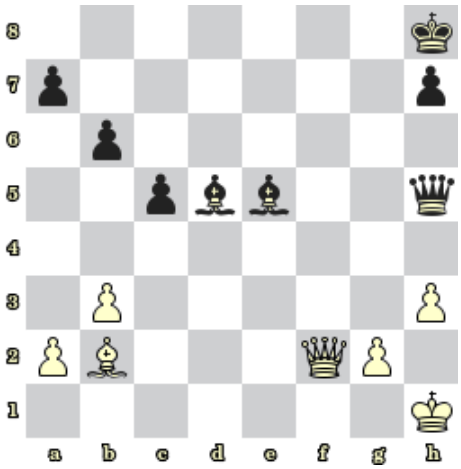

BNT – Najděte matovou kombinaci (828)*

*5)

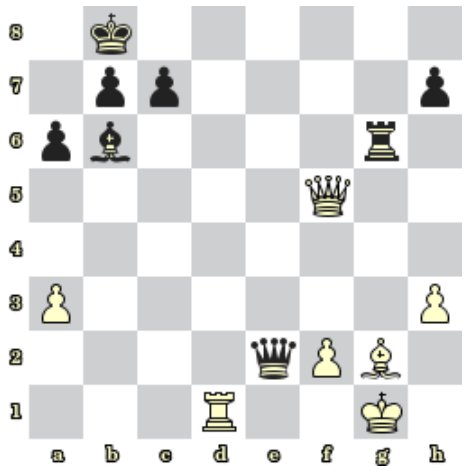

BNT – Najděte matovou kombinaci (838)*

*6)

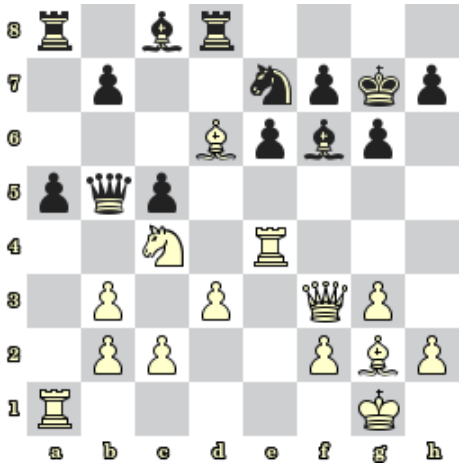

BNT – Najděte matovou kombinaci (835)*

*7)

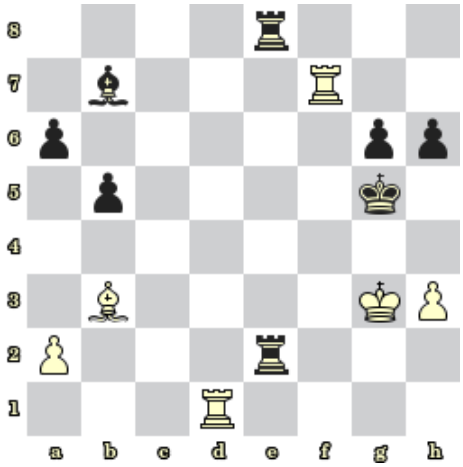

Bílý na tahu vyhraje (827)*

*8) BNT – Najděte matovou kombinaci (837)*

## Bonusové diagramy

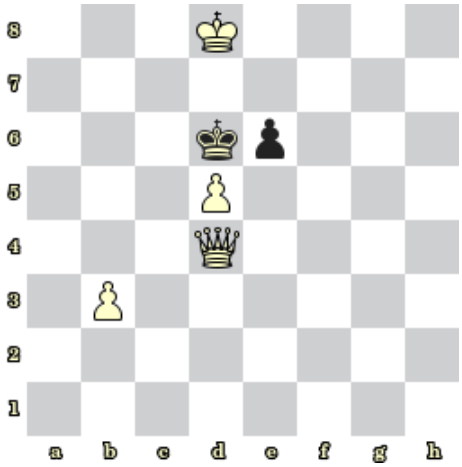

*9)

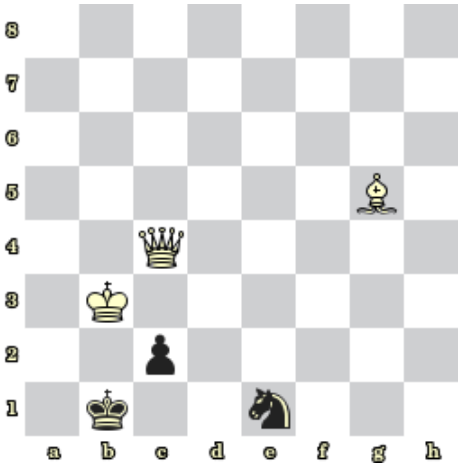

BNT – Najděte matovou kombinaci (839)*

*10) BNT – Najděte matovou kombinaci (840)*