Sada diagramů č. 3b - Zadání 6. 10. 2016 / Kontrola 13. 10. 2016

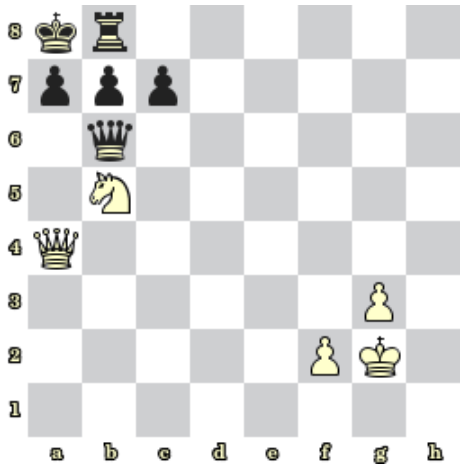

1) BNT – Najděte matovou kombinaci (851)

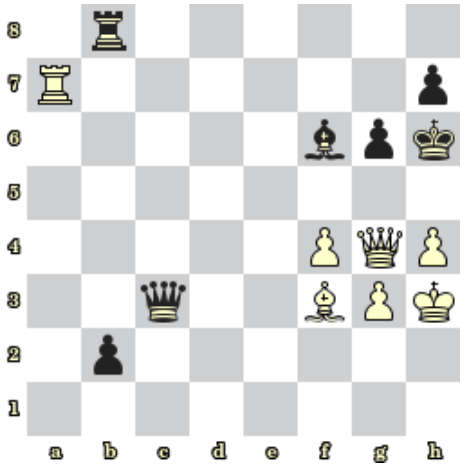

2) BNT – Najděte matovou kombinaci (852)

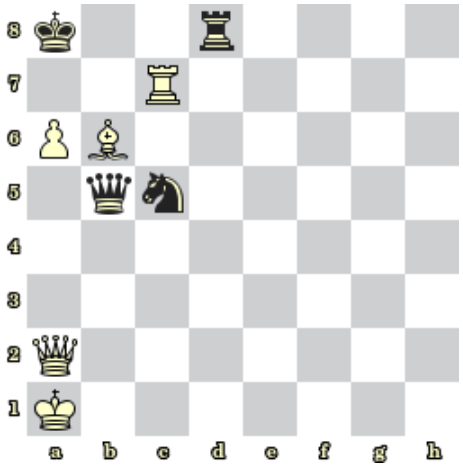

3) BNT – Najděte matovou kombinaci (853)

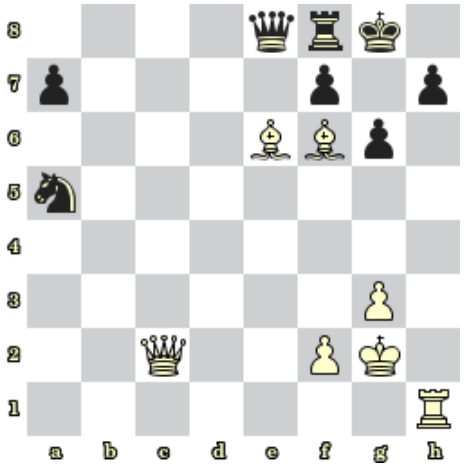

4) BNT – Najděte matovou kombinaci (854)

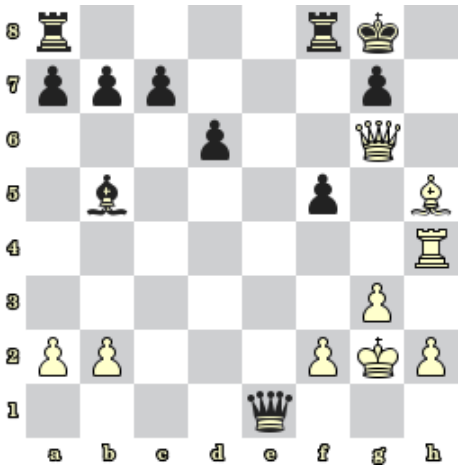

5) BNT – Najděte matovou kombinaci (855)

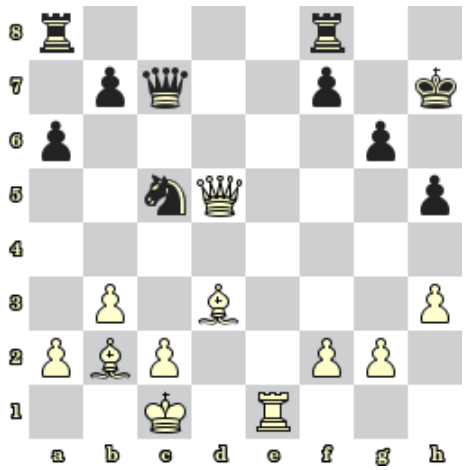

6) BNT – Najděte matovou kombinaci (856)

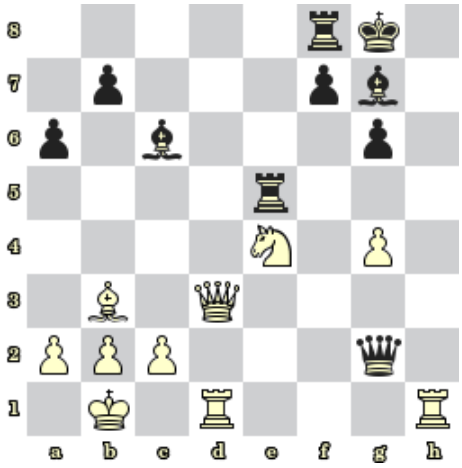

7) BNT – Najděte matovou kombinaci (857)

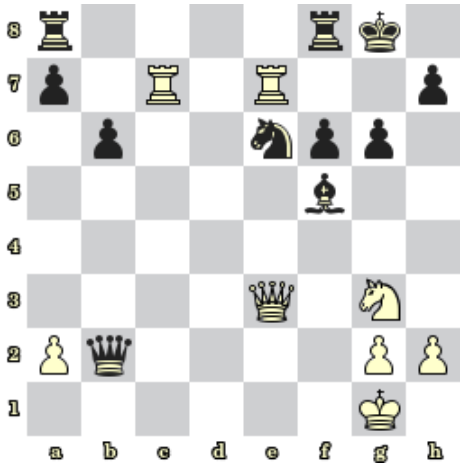

8) BNT – Najděte matovou kombinaci (859)

Bonusové diagramy

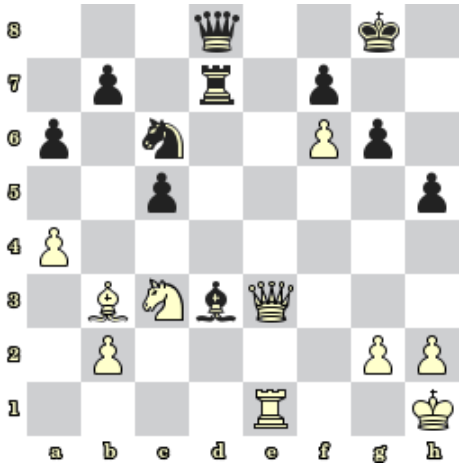

9) BNT – Najděte matovou kombinaci (858)

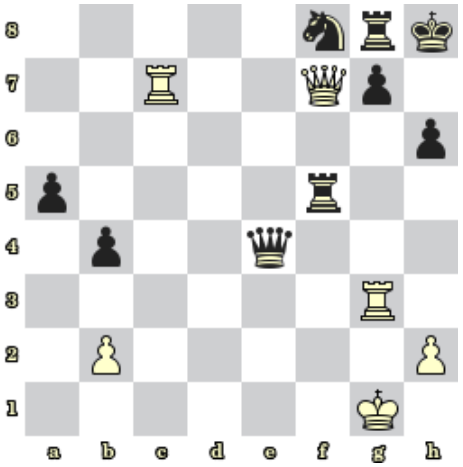

10) BNT – Najděte matovou kombinaci (860)