Sada diagramů č. 6c - Zadání 3. 11. 2016 / Kontrola 10. 11. 2016

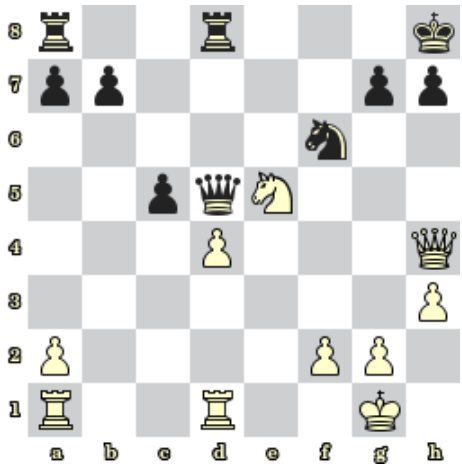

1) Bílý na tahu vyhraje (917)

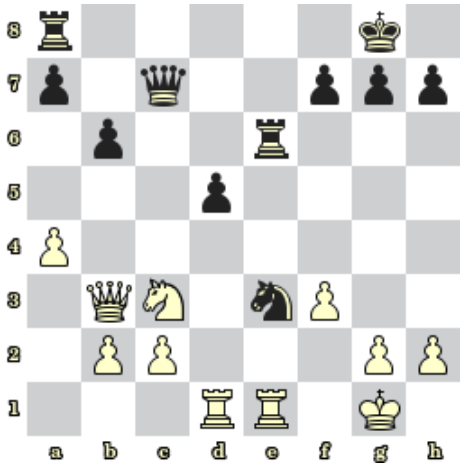

2) Bílý na tahu vyhraje (918)

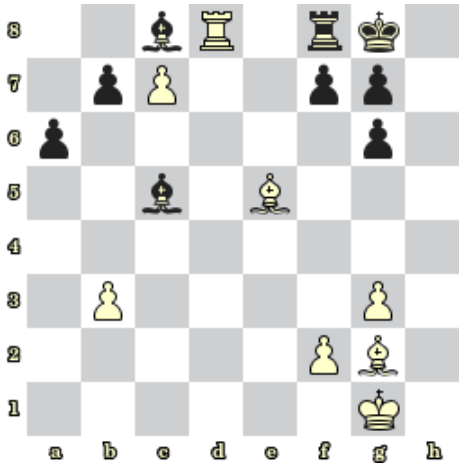

3) Bílý na tahu vyhraje (919)

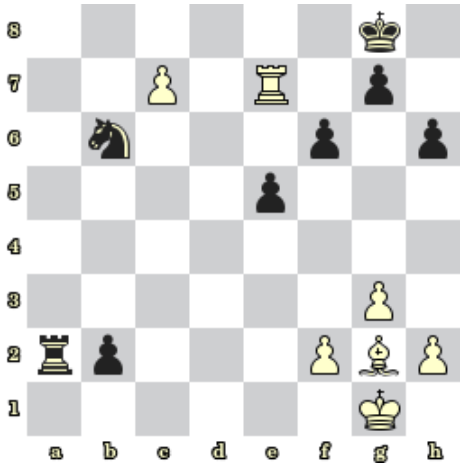

4) Bílý na tahu vyhraje (920)

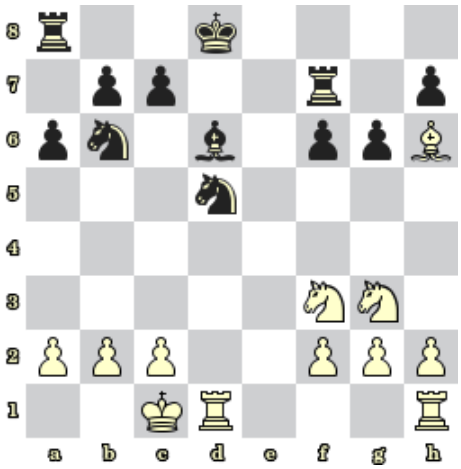

5) Bílý na tahu vyhraje (921)

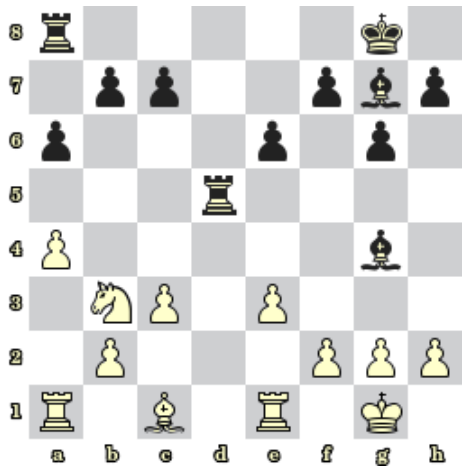

6) Bílý na tahu vyhraje (922)

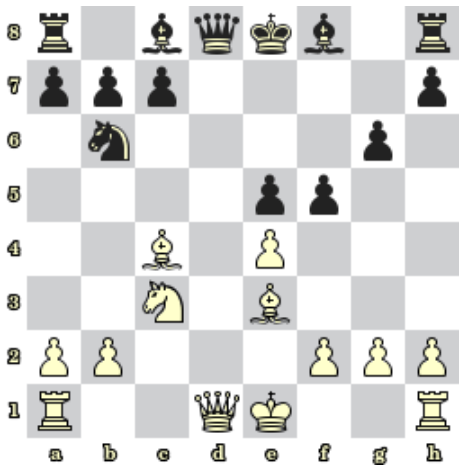

7) Bílý na tahu vyhraje (923)

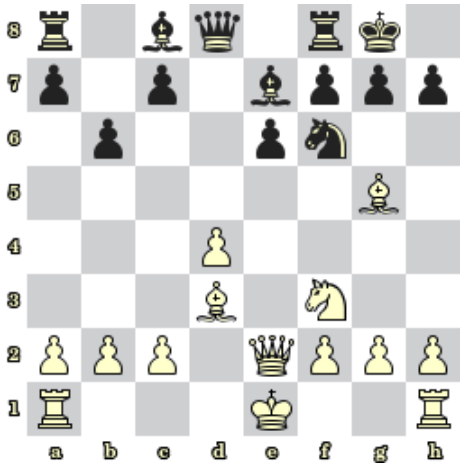

8) Bílý na tahu vyhraje (924)

Bonusové diagramy

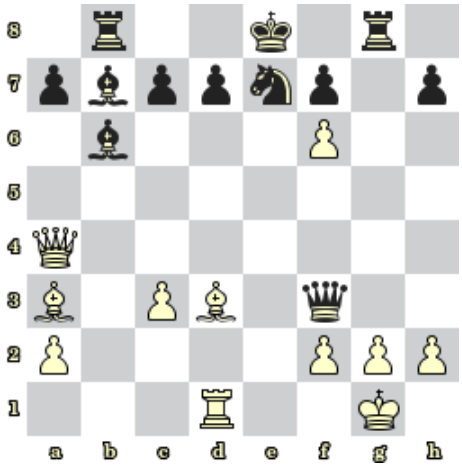

9) BNT – Najděte matovou kombinaci (928)

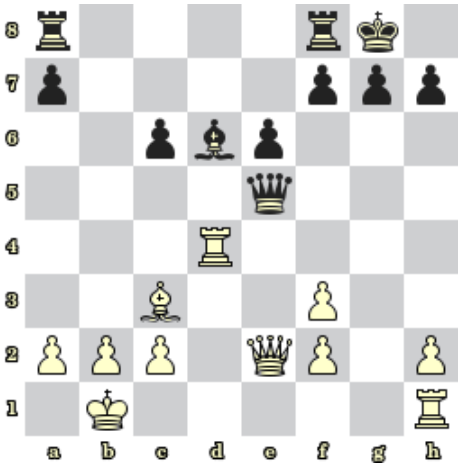

10) BNT – Napište varianty (930)