Sada diagramů č. 9b – Zadání 1. 12. 2016 / Kontrola 8. 12. 2016

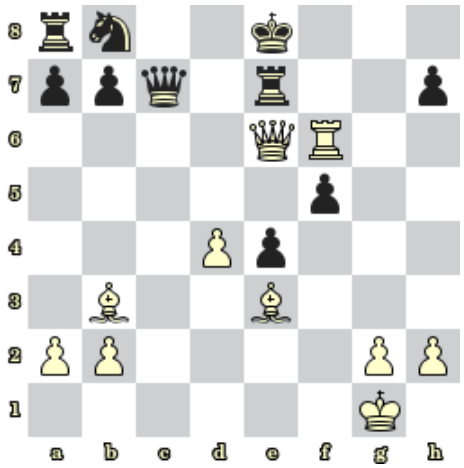

*1)

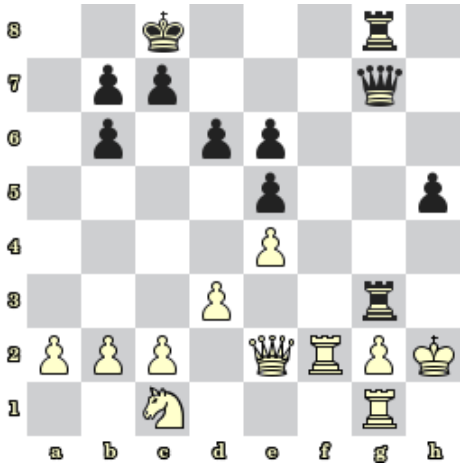

BNT – Najděte matovou kombinaci (987)*

*2)

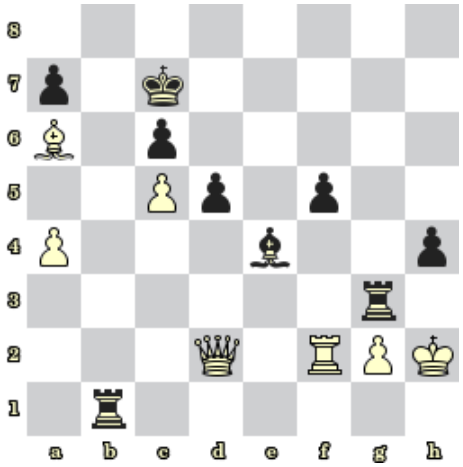

ČNT – Najděte matovou kombinaci (988)*

*3)

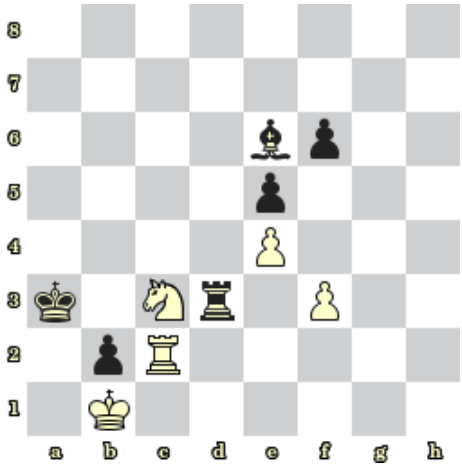

ČNT – Najděte matovou kombinaci (989)*

*4)

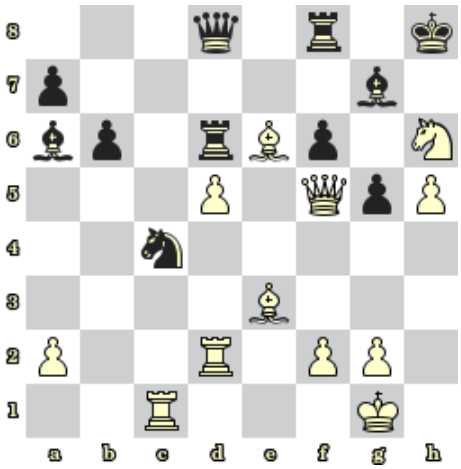

ČNT – Najděte matovou kombinaci (990)*

*5)

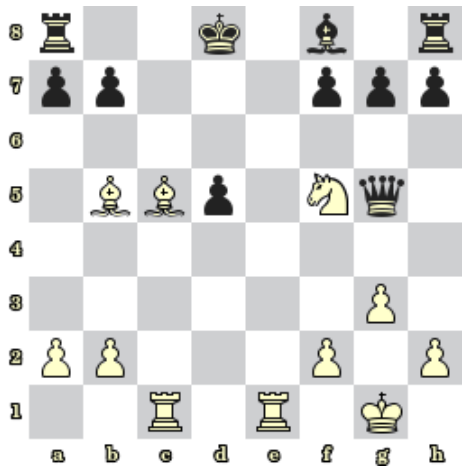

BNT – Najděte matovou kombinaci (991)*

*6)

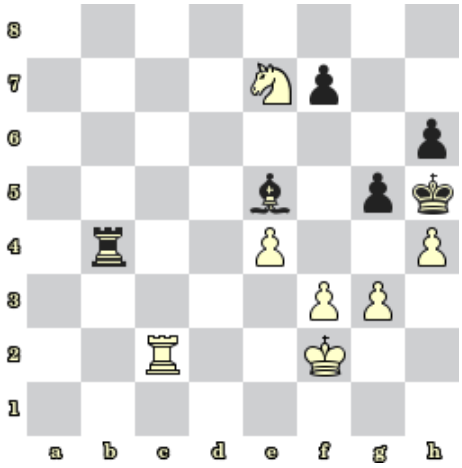

BNT – Najděte matovou kombinaci (992)*

*7)

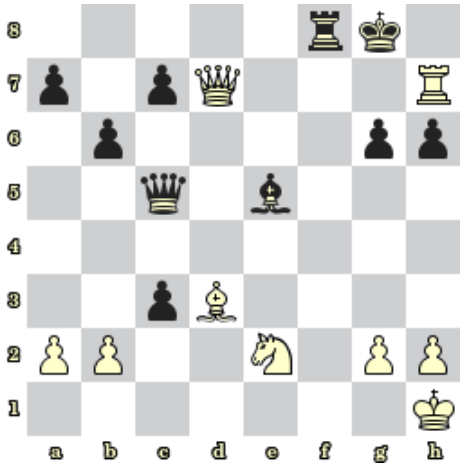

BNT – Najděte matovou kombinaci (957)*

8) BNT – Najděte matovou kombinaci (958)

Bonusové diagramy

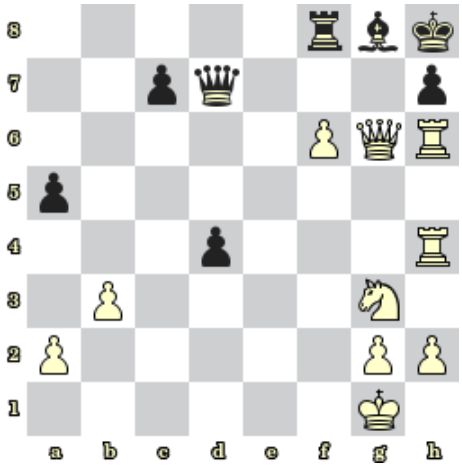

*9)

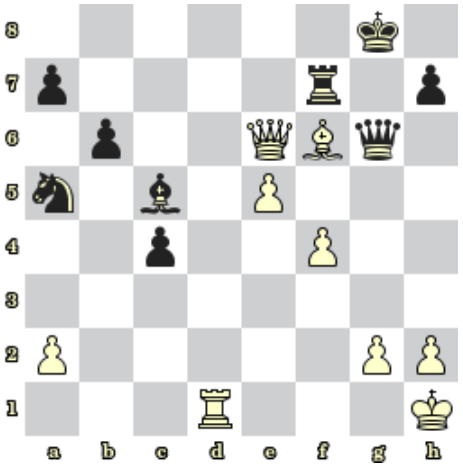

BNT – Najděte matovou kombinaci (973)*

10) BNT – Najděte matovou kombinaci (981)